www.smarteduhub.com

Location Entry Codes

As part of CIE's continual commitment to maintaining best practice in assessment, CIE uses different variants of some question papers for our most popular assessments with large and widespread candidature. The question papers are closely related and the relationships between them have been thoroughly established using our assessment expertise. All versions of the paper give assessment of equal standard.

The content assessed by the examination papers and the type of questions is unchanged.

This change means that for this component there are now two variant Question Papers, Mark Schemes and Principal Examiner's Reports where previously there was only one. For any individual country, it is intended that only one variant is used. This document contains both variants which will give all Centres access to even more past examination material than is usually the case.

The diagram shows the relationship between the Question Papers, Mark Schemes and Principal Examiners' Reports that are available.

Question Paper	**Mark Scheme**	**Principal Examiner's Report**
Introduction	Introduction	Introduction
First variant Question Paper	First variant Mark Scheme	First variant Principal Examiner's Report
Second variant Question Paper	Second variant Mark Scheme	Second variant Principal Examiner's Report

Who can I contact for further information on these changes?
Please direct any questions about this to CIE's Customer Services team at:
international@cie.org.uk

The titles for the variant items should correspond with the table above, so that at the top of the first page of the relevant part of the document and on the header, it has the words:

- First variant Question Paper / Mark Scheme / Principal Examiner's Report

or

- Second variant Question Paper / Mark Scheme / Principal Examiner's Report

as appropriate.

First Variant Question Paper

UNIVERSITY OF CAMBRIDGE INTERNATIONAL EXAMINATIONS
International General Certificate of Secondary Education

CHEMISTRY **0620/11**

Paper 1 Multiple Choice **May/June 2009**

45 Minutes

Additional Materials: Multiple Choice Answer Sheet
Soft clean eraser
Soft pencil (type B or HB is recommended)

READ THESE INSTRUCTIONS FIRST

Write in soft pencil.
Do not use staples, paper clips, highlighters, glue or correction fluid.
Write your name, Centre number and candidate number on the Answer Sheet in the spaces provided unless this has been done for you.

There are **forty** questions on this paper. Answer **all** questions. For each question there are four possible answers **A**, **B**, **C** and **D**.
Choose the **one** you consider correct and record your choice in **soft pencil** on the separate Answer Sheet.

Read the instructions on the Answer Sheet very carefully.

Each correct answer will score one mark. A mark will not be deducted for a wrong answer.
Any rough working should be done in this booklet.
A copy of the Periodic Table is printed on page 16.
You may use a calculator.

This document consists of **15** printed pages and **1** blank page.

© UCLES 2009

1

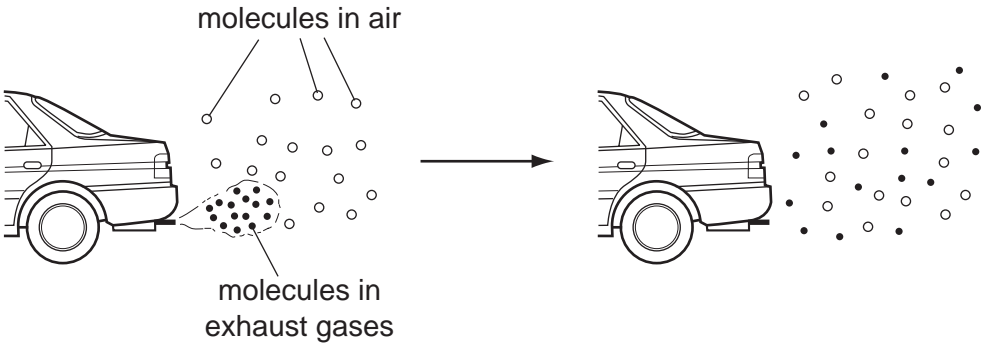

The diagram shows how the molecules in the exhaust gases diffuse into the air.

Which statement describes what happens to these molecules next?

A The molecules fall to the ground because they are heavier than air molecules.

B The molecules go back together as they cool.

C The molecules spread further into the air.

D The molecules stay where they are.

2 A student takes 2 g samples of calcium carbonate and adds them to 20 cm^3 samples of dilute hydrochloric acid at different temperatures. She measures how long it takes for the effervescence to stop.

Which apparatus does she use?

	balance	clock	filter funnel	measuring cylinder	thermometer
A	✓	✓	✓	✓	✗
B	✓	✓	✗	✓	✓
C	✓	✗	✓	✓	✓
D	✗	✓	✓	✗	✓

3

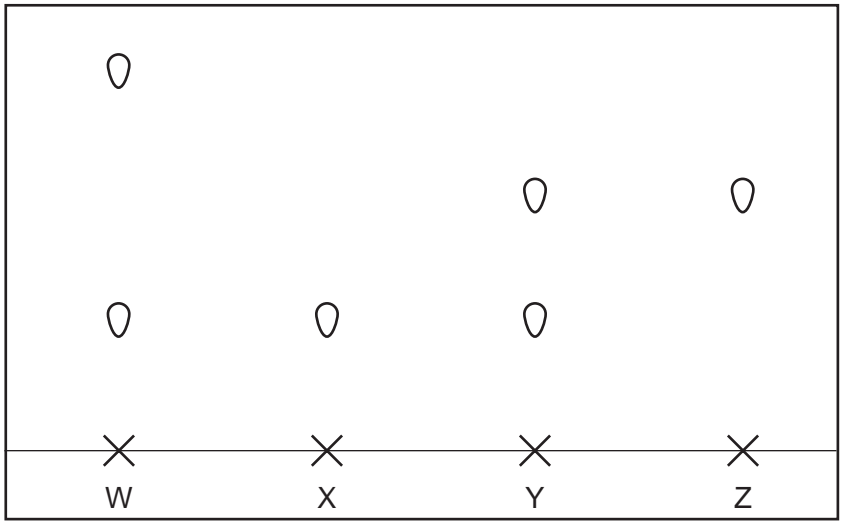

The diagram shows the paper chromatograms of four substances, W, X, Y and Z.

Which two substances are pure?

A W and X **B** W and Y **C** X and Y **D** X and Z

4 An element S has the proton number 18. The next element in the Periodic Table is an element T.

Which statement is correct?

A Element T has one more electron in its outer shell than element S.

B Element T has one more electron shell than element S.

C Element T is in the same group of the Periodic Table as element S.

D Element T is in the same period of the Periodic Table as element S.

5 Which numbers are added together to give the nucleon number of an ion?

A number of electrons + number of neutrons

B number of electrons + number of protons

C number of electrons + number of protons + number of neutrons

D number of protons + number of neutrons

6 The electronic configuration of an ion is 2.8.8.

What could this ion be?

	S^{2-}	Ca^{2+}
A	✓	✓
B	✓	✗
C	✗	✓
D	✗	✗

7 The diagrams show the structures of two forms, P and Q, of a solid element.

P

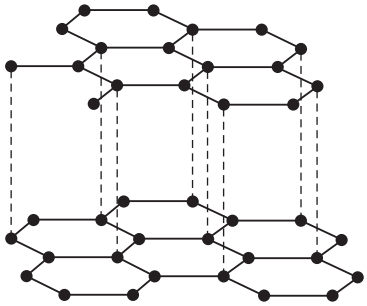

Q

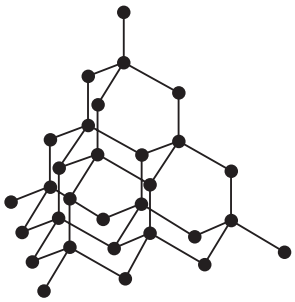

What are suitable uses of P and Q, based on their structures?

	use of solid P	use of solid Q
A	drilling	drilling
B	drilling	lubricating
C	lubricating	drilling
D	lubricating	lubricating

8 Element V forms an acidic, covalent oxide.

Which row in the table shows how many electrons there could be in the outer shell of an atom of V?

	1	2	6	7
A	✓	✗	✗	✗
B	✓	✓	✗	✗
C	✗	✗	✗	✓
D	✗	✗	✓	✓

© UCLES 2009

9 When sodium chloride is formed from its elements, each chlorine atom ……1…… one ……2…….

Which words correctly complete gaps 1 and 2?

	1	2
A	gains	electron
B	gains	proton
C	loses	electron
D	loses	proton

10 Nitrogen and hydrogen react together to form ammonia.

$$N_2 + 3H_2 \rightarrow 2NH_3$$

When completely converted, 7 tonnes of nitrogen gives 8.5 tonnes of ammonia.

How much nitrogen will be needed to produce 34 tonnes of ammonia?

A 7 tonnes **B** 8.5 tonnes **C** 28 tonnes **D** 34 tonnes

11 Which relative molecular mass, M_r, is **not** correct for the molecule given?

	molecule	M_r
A	ammonia, NH_3	17
B	carbon dioxide, CO_2	44
C	methane, CH_4	16
D	oxygen, O_2	16

12 Aluminium is extracted from its oxide by electrolysis.

The oxide is dissolved in ……1…… cryolite and aluminium is deposited at the ……2……

Which words correctly complete gaps 1 and 2?

	1	2
A	aqueous	cathode
B	aqueous	anode
C	molten	cathode
D	molten	anode

13

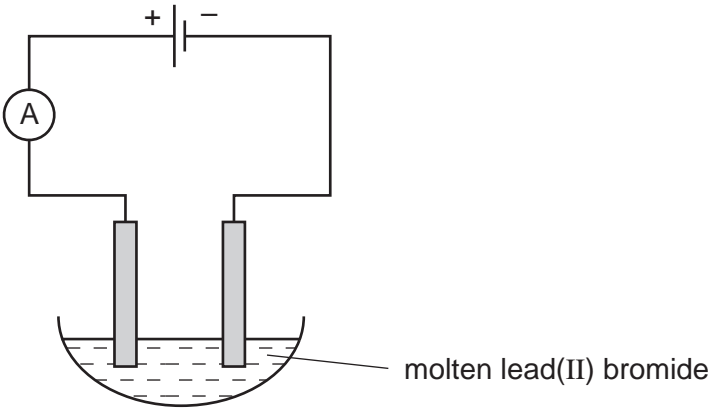

Molten lead(II) bromide is electrolysed as shown.

Which ions are discharged at each electrode?

	positive electrode	negative electrode
A	Pb^{+}	Br^{2-}
B	Pb^{2+}	Br^{-}
C	Br^{2-}	Pb^{+}
D	Br^{-}	Pb^{2+}

14 Which of these elements could be formed at the anode when a molten salt is electrolysed?

A copper

B iodine

C lithium

D strontium

15

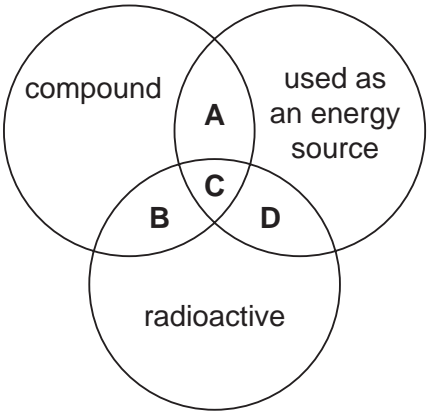

The diagram shows some properties that substances may have.

To which labelled part of the diagram does ^{235}U belong?

16

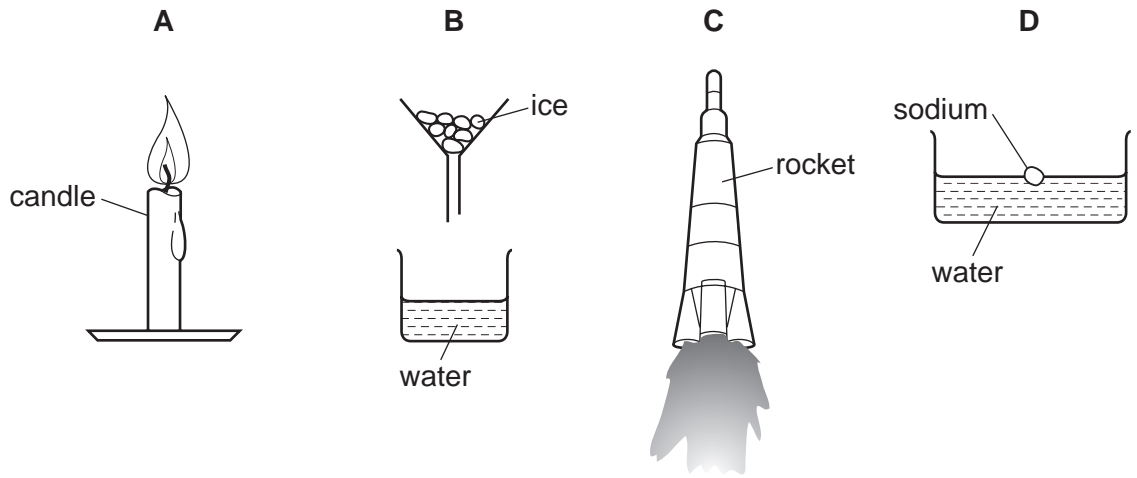

Which diagram shows a process in which an endothermic change is taking place?

17 The equation shows a reaction that is reversed by changing the conditions.

forward reaction

$$CuSO_4.5H_2O \rightarrow CuSO_4 + 5H_2O$$

How can the forward reaction be reversed?

	by adding water	by heating
A	✓	✓
B	✓	✗
C	✗	✓
D	✗	✗

18 The reactions shown may occur in the air during a thunder storm.

$N_2 + O_2 \rightarrow 2NO$

$2NO + O_2 \rightarrow 2NO_2$

$NO + O_3 \rightarrow NO_2 + O_2$

Which line shows what happens to the reactant molecules in each of these reactions?

	N_2	NO	O_3
A	oxidised	oxidised	oxidised
B	oxidised	oxidised	reduced
C	reduced	reduced	oxidised
D	reduced	reduced	reduced

19 Which does **not** increase the speed of a reaction?

A adding a catalyst

B increasing the concentration of one of the reactants

C increasing the particle size of one of the reactants

D increasing the temperature

20 Aqueous sodium hydroxide is added to a solution of a salt. A blue precipitate is formed which does not dissolve in excess.

Aluminium foil is added to the mixture and the mixture is warmed. A gas is produced that turns damp red litmus paper blue.

What is the name of the salt?

A ammonium nitrate

B ammonium sulfate

C copper(II) nitrate

D copper(II) sulfate

21

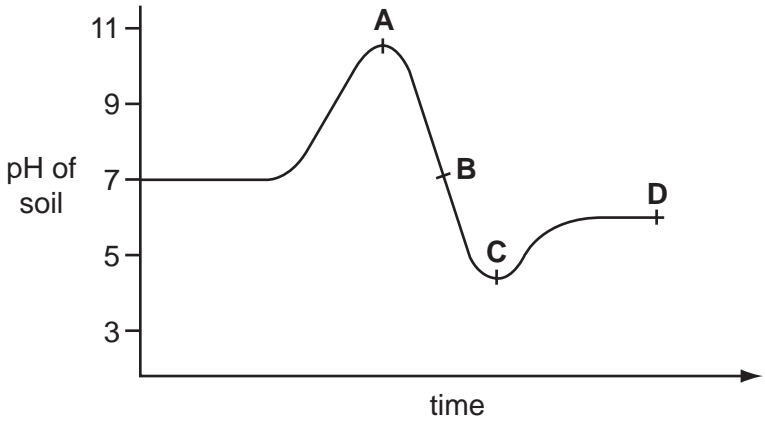

The graph shows how the pH of soil in a field changed over time.

At which point was the soil neutral?

22 An element E is burned in air. A white solid oxide is formed.

The oxide is tested with damp red litmus paper. The paper turns blue.

What is element E?

A calcium

B carbon

C iodine

D sulfur

23

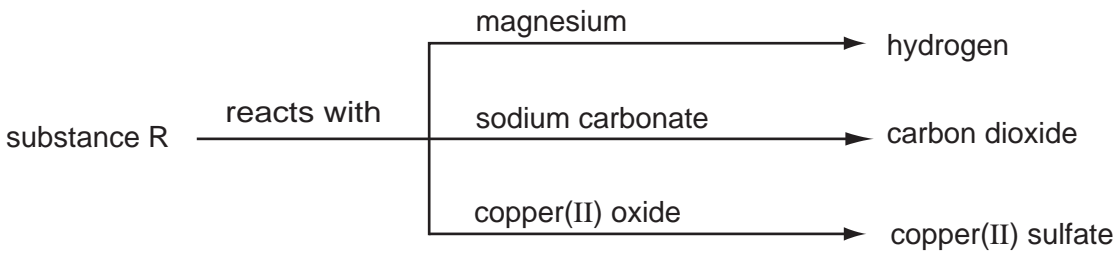

Some reactions of a substance, R, are shown in the diagram.

What type of substance is R**?**

A an acid

B a base

C an element

D a salt

24 Which statement describes the trends going down group VII of the Periodic Table?

A The boiling point and melting point both decrease.

B The boiling point and melting point both increase.

C The boiling point decreases but the melting point increases.

D The boiling point increases but the melting point decreases.

25 An inert atmosphere is needed in a lamp to lengthen the useful life of the metal filament.

Why is argon, rather than helium, used for this purpose?

	argon is more abundant in the air	argon is less dense than helium
A	✓	✓
B	✓	✗
C	✗	✓
D	✗	✗

26 The sulfate of element F is green.

Which other properties is element F likely to have?

	density	melting point
A	high	high
B	high	low
C	low	high
D	low	low

27 Which diagram represents the structure of an alloy?

A

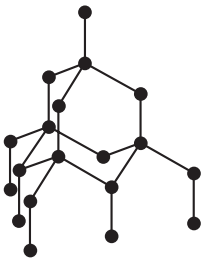

B

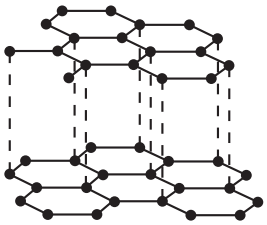

C

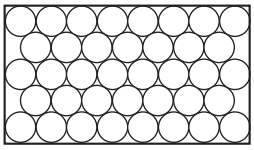

D

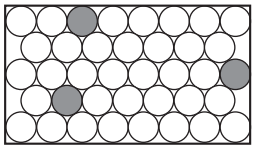

28 In a blast furnace, iron(III) oxide is converted to iron and carbon monoxide is converted to carbon dioxide.

$$Fe_2O_3 + 3CO \rightarrow 2Fe + 3CO_2$$

What happens to each of these reactants?

A Both iron(III) oxide and carbon monoxide are oxidised.

B Both iron(III) oxide and carbon monoxide are reduced.

C Iron(III) oxide is oxidised and carbon monoxide is reduced.

D Iron(III) oxide is reduced and carbon monoxide is oxidised.

© UCLES 2009

29 The table gives information about three different metals G, H and J.

metal	does it react with	
	water	steam
G	✗	✗
H	✓	✓
J	✗	✓

key
✓ = does react
✗ = does not react

What is the order of reactivity of these metals?

	most reactive →		least reactive
A	G	H	J
B	H	G	J
C	H	J	G
D	J	H	G

30 Which property do all metals have?

A They are hard.

B They conduct electricity.

C They form acidic oxides.

D They react with water.

31 Stainless steel is an alloy of iron and other metals. It is strong and does not rust but it costs much more than normal steel.

What is **not** made from stainless steel?

A cutlery

B pipes in a chemical factory

C railway lines

D saucepans

32 Substance K reacts with sodium carbonate to form a gas.

The gas turns limewater cloudy.

What is substance K and which process takes place in the reaction?

	K	process
A	ethanol	combustion
B	ethanol	neutralisation
C	hydrochloric acid	combustion
D	hydrochloric acid	neutralisation

33

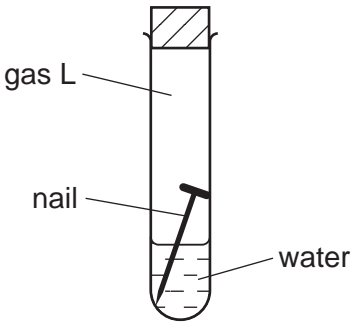

An iron nail is placed in a closed test-tube, containing gas L.

The nail rusts.

What is gas L?

A carbon dioxide

B hydrogen

C nitrogen

D oxygen

34 Which statements are correct?

1 Carbon monoxide is responsible for the production of ‘acid rain’.

2 Oxides of nitrogen are present in car exhausts.

3 Sulfur dioxide can be produced by the combustion of fossil fuels.

A 1 and 2 only

B 1 and 3 only

C 2 and 3 only

D 1, 2 and 3

© UCLES 2009

35

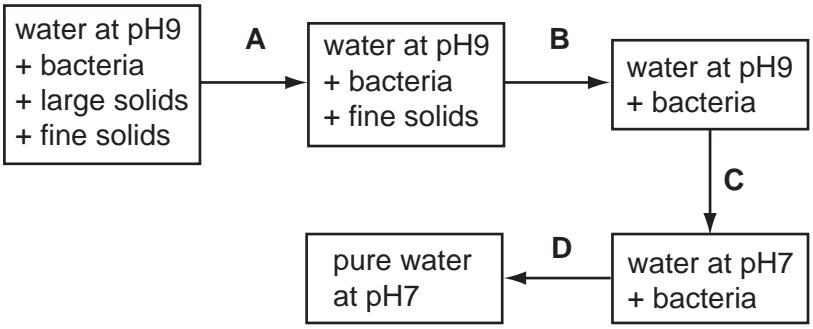

The diagram shows stages in the purification of water.

Which stage uses chlorine?

36 Which element is **not** added to a fertiliser?

A aluminium

B nitrogen

C phosphorus

D potassium

37 A compound has the formula $CH_3CH_2CH{=}CH_2$.

Which row in the table shows the type of compound and the colour change when aqueous bromine is added?

	type of compound	colour change
A	saturated	brown to colourless
B	saturated	colourless to brown
C	unsaturated	brown to colourless
D	unsaturated	colourless to brown

38

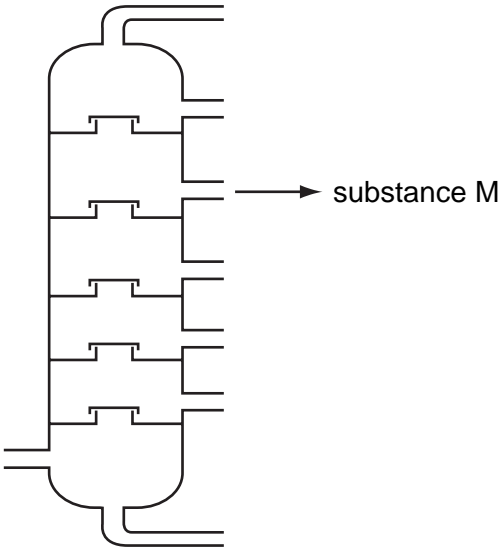

The diagram shows an industrial process. Substance M is one of the substances produced by this process and is used as aircraft fuel.

What is this process and what is substance M?

	process	substance M
A	fractional distillation	paraffin
B	fractional distillation	petrol
C	thermal decomposition	paraffin
D	thermal decomposition	petrol

39

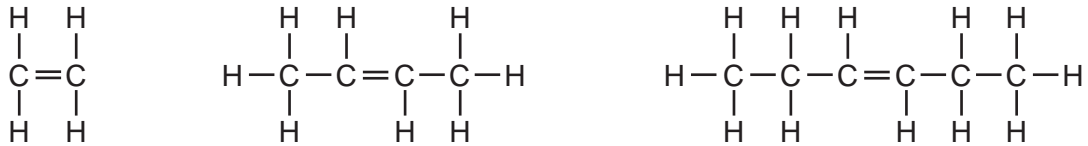

The structures of three compounds are shown.

Why do these substances all belong to the same homologous series?

A They all contain an even number of carbon atoms.

B They all contain the same functional group.

C They are all hydrocarbons.

D They are all saturated.

40 Which bond is **not** in a molecule of ethanoic acid?

A C–O **B** C=O **C** C=C **D** O–H

BLANK PAGE

DATA SHEET
The Periodic Table of the Elements

Group I	Group II											Group III	Group IV	Group V	Group VI	Group VII	Group 0
							1 **H** Hydrogen 1										4 **He** Helium 2
7 **Li** Lithium 3	9 **Be** Beryllium 4											11 **B** Boron 5	12 **C** Carbon 6	14 **N** Nitrogen 7	16 **O** Oxygen 8	19 **F** Fluorine 9	20 **Ne** Neon 10
23 **Na** Sodium 11	24 **Mg** Magnesium 12											27 **Al** Aluminium 13	28 **Si** Silicon 14	31 **P** Phosphorus 15	32 **S** Sulfur 16	35.5 **Cl** Chlorine 17	40 **Ar** Argon 18
39 **K** Potassium 19	40 **Ca** Calcium 20	45 **Sc** Scandium 21	48 **Ti** Titanium 22	51 **V** Vanadium 23	52 **Cr** Chromium 24	55 **Mn** Manganese 25	56 **Fe** Iron 26	59 **Co** Cobalt 27	59 **Ni** Nickel 28	64 **Cu** Copper 29	65 **Zn** Zinc 30	70 **Ga** Gallium 31	73 **Ge** Germanium 32	75 **As** Arsenic 33	79 **Se** Selenium 34	80 **Br** Bromine 35	84 **Kr** Krypton 36
85 **Rb** Rubidium 37	88 **Sr** Strontium 38	89 **Y** Yttrium 39	91 **Zr** Zirconium 40	93 **Nb** Niobium 41	96 **Mo** Molybdenum 42	**Tc** Technetium 43	101 **Ru** Ruthenium 44	103 **Rh** Rhodium 45	106 **Pd** Palladium 46	108 **Ag** Silver 47	112 **Cd** Cadmium 48	115 **In** Indium 49	119 **Sn** Tin 50	122 **Sb** Antimony 51	128 **Te** Tellurium 52	127 **I** Iodine 53	131 **Xe** Xenon 54
133 **Cs** Caesium 55	137 **Ba** Barium 56	139 **La** Lanthanum 57 *	178 **Hf** Hafnium 72	181 **Ta** Tantalum 73	184 **W** Tungsten 74	186 **Re** Rhenium 75	190 **Os** Osmium 76	192 **Ir** Iridium 77	195 **Pt** Platinum 78	197 **Au** Gold 79	201 **Hg** Mercury 80	204 **Tl** Thallium 81	207 **Pb** Lead 82	209 **Bi** Bismuth 83	**Po** Polonium 84	**At** Astatine 85	**Rn** Radon 86
Fr Francium 87	226 **Ra** Radium 88	227 **Ac** Actinium 89 †															

140 **Ce** Cerium 58	141 **Pr** Praseodymium 59	144 **Nd** Neodymium 60	**Pm** Promethium 61	150 **Sm** Samarium 62	152 **Eu** Europium 63	157 **Gd** Gadolinium 64	159 **Tb** Terbium 65	162 **Dy** Dysprosium 66	165 **Ho** Holmium 67	167 **Er** Erbium 68	169 **Tm** Thulium 69	173 **Yb** Ytterbium 70	175 **Lu** Lutetium 71
232 **Th** Thorium 90	**Pa** Protactinium 91	238 **U** Uranium 92	**Np** Neptunium 93	**Pu** Plutonium 94	**Am** Americium 95	**Cm** Curium 96	**Bk** Berkelium 97	**Cf** Californium 98	**Es** Einsteinium 99	**Fm** Fermium 100	**Md** Mendelevium 101	**No** Nobelium 102	**Lr** Lawrencium 103

*58-71 Lanthanoid series
†90-103 Actinoid series

Key

a	a = relative atomic mass
X	**X** = atomic symbol
b	b = proton (atomic) number

The volume of one mole of any gas is 24 dm^3 at room temperature and pressure (r.t.p.).

Permission to reproduce items where third-party owned material protected by copyright is included has been sought and cleared where possible. Every reasonable effort has been made by the publisher (UCLES) to trace copyright holders, but if any items requiring clearance have unwittingly been included, the publisher will be pleased to make amends at the earliest possible opportunity.

University of Cambridge International Examinations is part of the Cambridge Assessment Group. Cambridge Assessment is the brand name of University of Cambridge Local Examinations Syndicate (UCLES), which is itself a department of the University of Cambridge.

Second Variant Question Paper

UNIVERSITY OF CAMBRIDGE INTERNATIONAL EXAMINATIONS
International General Certificate of Secondary Education

CHEMISTRY **0620/12**

Paper 1 Multiple Choice **May/June 2009**

45 minutes

Additional Materials: Multiple Choice Answer Sheet
Soft clean eraser
Soft pencil (type B or HB is recommended)

READ THESE INSTRUCTIONS FIRST

Write in soft pencil.
Do not use staples, paper clips, highlighters, glue or correction fluid.
Write your name, Centre number and candidate number on the Answer Sheet in the spaces provided unless this has been done for you.

There are **forty** questions on this paper. Answer **all** questions. For each question there are four possible answers **A**, **B**, **C** and **D**.
Choose the **one** you consider correct and record your choice in **soft pencil** on the separate Answer Sheet.

Read the instructions on the Answer Sheet very carefully.

Each correct answer will score one mark. A mark will not be deducted for a wrong answer.
Any rough working should be done in this booklet.
A copy of the Periodic Table is printed on page 16.
You may use a calculator.

This document consists of **15** printed pages and **1** blank page.

© UCLES 2009

1

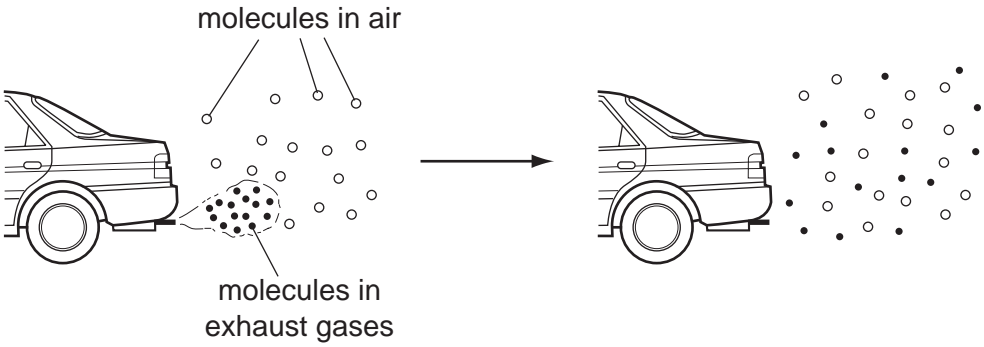

The diagram shows how the molecules in the exhaust gases diffuse into the air.

Which statement describes what happens to these molecules next?

A The molecules fall to the ground because they are heavier than air molecules.

B The molecules go back together as they cool.

C The molecules spread further into the air.

D The molecules stay where they are.

2

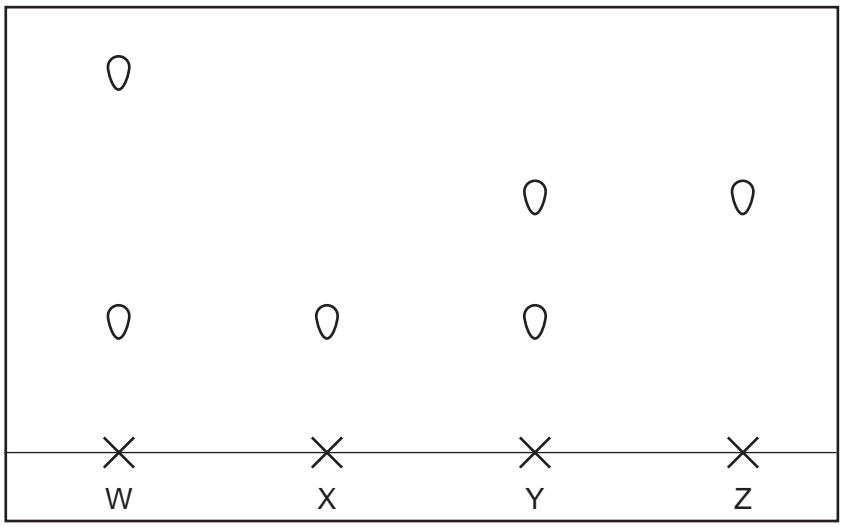

The diagram shows the paper chromatograms of four substances, W, X, Y and Z.

Which two substances are pure?

A W and X **B** W and Y **C** X and Y **D** X and Z

3 A student takes 2 g samples of calcium carbonate and adds them to 20 cm^3 samples of dilute hydrochloric acid at different temperatures. She measures how long it takes for the effervescence to stop.

Which apparatus does she use?

	balance	clock	filter funnel	measuring cylinder	thermometer
A	✓	✓	✓	✓	✗
B	✓	✓	✗	✓	✓
C	✓	✗	✓	✓	✓
D	✗	✓	✓	✗	✓

4 The diagrams show the structures of two forms, P and Q, of a solid element.

P

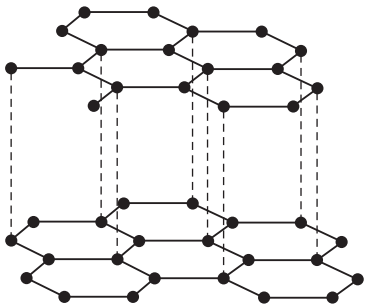

Q

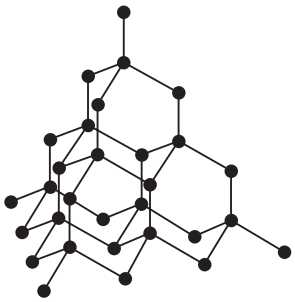

What are suitable uses of P and Q, based on their structures?

	use of solid P	use of solid Q
A	drilling	drilling
B	drilling	lubricating
C	lubricating	drilling
D	lubricating	lubricating

5 An element S has the proton number 18. The next element in the Periodic Table is an element T.

Which statement is correct?

A Element T has one more electron in its outer shell than element S.

B Element T has one more electron shell than element S.

C Element T is in the same group of the Periodic Table as element S.

D Element T is in the same period of the Periodic Table as element S.

6 Element V forms an acidic, covalent oxide.

Which row in the table shows how many electrons there could be in the outer shell of an atom of V?

	1	2	6	7
A	✓	✗	✗	✗
B	✓	✓	✗	✗
C	✗	✗	✗	✓
D	✗	✗	✓	✓

7 Which numbers are added together to give the nucleon number of an ion?

A number of electrons + number of neutrons

B number of electrons + number of protons

C number of electrons + number of protons + number of neutrons

D number of protons + number of neutrons

8 When sodium chloride is formed from its elements, each chlorine atom ……1…… one ……2…….

Which words correctly complete gaps 1 and 2?

	1	2
A	gains	electron
B	gains	proton
C	loses	electron
D	loses	proton

9 The electronic configuration of an ion is 2.8.8.

What could this ion be?

	S^{2-}	Ca^{2+}
A	✓	✓
B	✓	✗
C	✗	✓
D	✗	✗

© UCLES 2009

10 Nitrogen and hydrogen react together to form ammonia.

$$N_2 + 3H_2 \rightarrow 2NH_3$$

When completely converted, 7 tonnes of nitrogen gives 8.5 tonnes of ammonia.

How much nitrogen will be needed to produce 34 tonnes of ammonia?

A 7 tonnes **B** 8.5 tonnes **C** 28 tonnes **D** 34 tonnes

11 Which relative molecular mass, M_r, is **not** correct for the molecule given?

	molecule	M_r
A	ammonia, NH_3	17
B	carbon dioxide, CO_2	44
C	methane, CH_4	16
D	oxygen, O_2	16

12 Which of these elements could be formed at the anode when a molten salt is electrolysed?

A copper

B iodine

C lithium

D strontium

13 Aluminium is extracted from its oxide by electrolysis.

The oxide is dissolved in ……1…… cryolite and aluminium is deposited at the ……2……

Which words correctly complete gaps 1 and 2?

	1	2
A	aqueous	cathode
B	aqueous	anode
C	molten	cathode
D	molten	anode

14

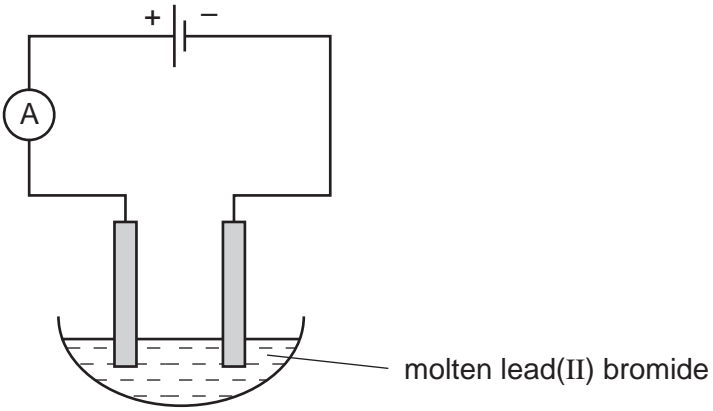

Molten lead(II) bromide is electrolysed as shown.

Which ions are discharged at each electrode?

	positive electrode	negative electrode
A	Pb^{+}	Br^{2-}
B	Pb^{2+}	Br^{-}
C	Br^{2-}	Pb^{+}
D	Br^{-}	Pb^{2+}

15

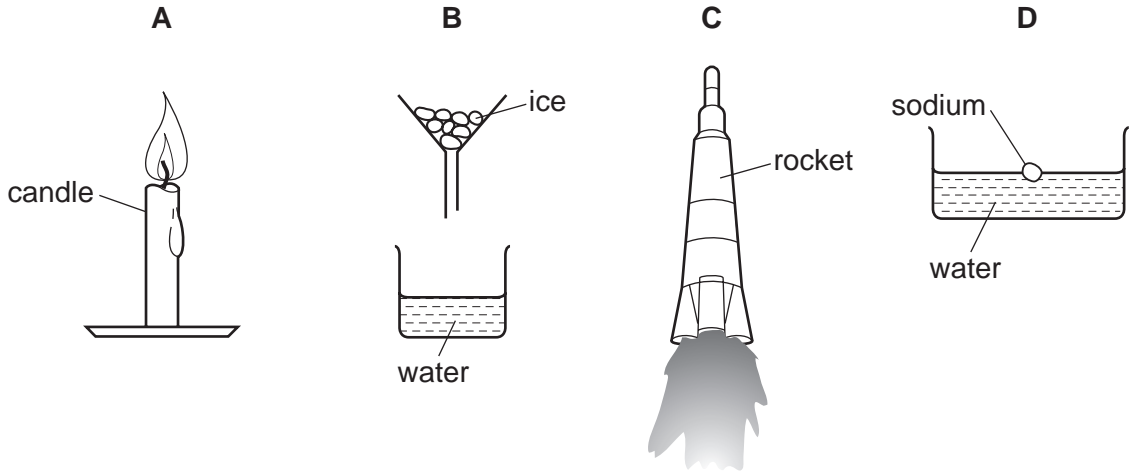

Which diagram shows a process in which an endothermic change is taking place?

16

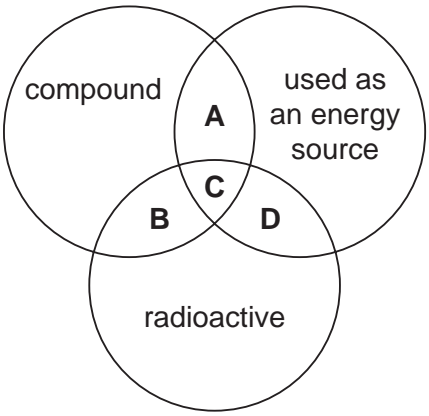

The diagram shows some properties that substances may have.

To which labelled part of the diagram does ^{235}U belong?

17 The equation shows a reaction that is reversed by changing the conditions.

forward reaction

$$CuSO_4.5H_2O \rightarrow CuSO_4 + 5H_2O$$

How can the forward reaction be reversed?

	by adding water	by heating
A	✓	✓
B	✓	✗
C	✗	✓
D	✗	✗

18 Which does **not** increase the speed of a reaction?

A adding a catalyst

B increasing the concentration of one of the reactants

C increasing the particle size of one of the reactants

D increasing the temperature

19

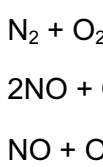

The reactions shown may occur in the air during a thunder storm.

$N_2 + O_2 \rightarrow 2NO$

$2NO + O_2 \rightarrow 2NO_2$

$NO + O_3 \rightarrow NO_2 + O_2$

Which line shows what happens to the reactant molecules in each of these reactions?

	N_2	NO	O_3
A	oxidised	oxidised	oxidised
B	oxidised	oxidised	reduced
C	reduced	reduced	oxidised
D	reduced	reduced	reduced

20

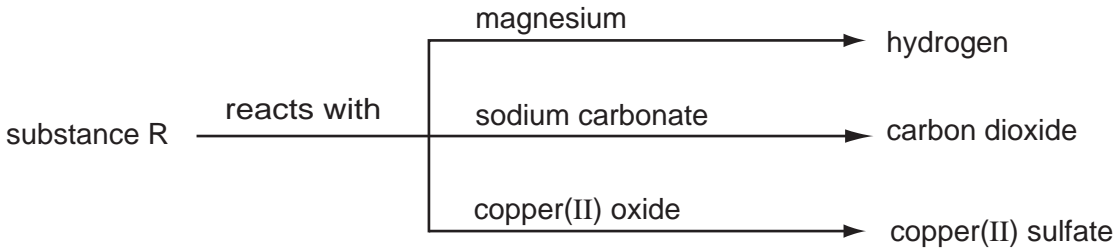

Some reactions of a substance, R, are shown in the diagram.

What type of substance is R?

A an acid

B a base

C an element

D a salt

21 An element E is burned in air. A white solid oxide is formed.

The oxide is tested with damp red litmus paper. The paper turns blue.

What is element E?

A calcium

B carbon

C iodine

D sulfur

22

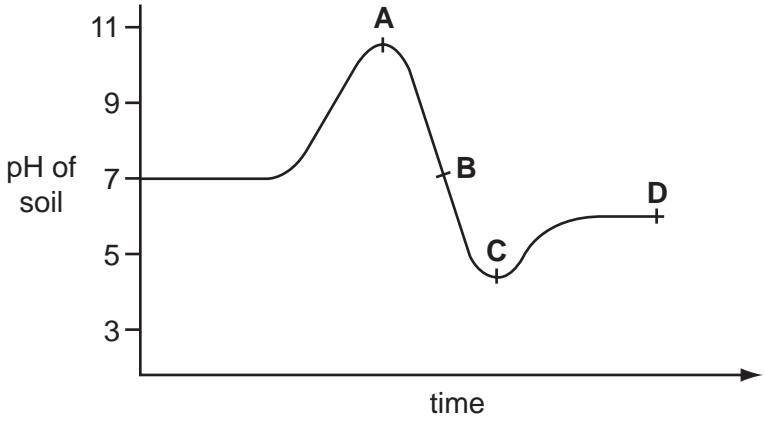

The graph shows how the pH of soil in a field changed over time.

At which point was the soil neutral?

23 Aqueous sodium hydroxide is added to a solution of a salt. A blue precipitate is formed which does not dissolve in excess.

Aluminium foil is added to the mixture and the mixture is warmed. A gas is produced that turns damp red litmus paper blue.

What is the name of the salt?

A ammonium nitrate

B ammonium sulfate

C copper(II) nitrate

D copper(II) sulfate

24 Which statement describes the trends going down group VII of the Periodic Table?

A The boiling point and melting point both decrease.

B The boiling point and melting point both increase.

C The boiling point decreases but the melting point increases.

D The boiling point increases but the melting point decreases.

25 The sulfate of element F is green.

Which other properties is element F likely to have?

	density	melting point
A	high	high
B	high	low
C	low	high
D	low	low

26 Which diagram represents the structure of an alloy?

A

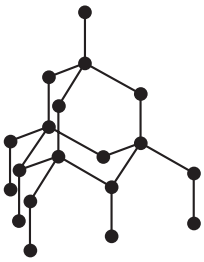

B

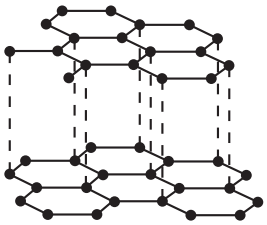

C

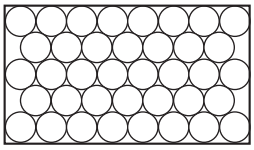

D

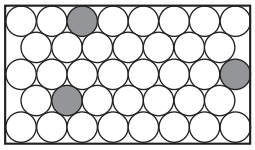

27 An inert atmosphere is needed in a lamp to lengthen the useful life of the metal filament.

Why is argon, rather than helium, used for this purpose?

	argon is more abundant in the air	argon is less dense than helium
A	✓	✓
B	✓	✗
C	✗	✓
D	✗	✗

28 In a blast furnace, iron(III) oxide is converted to iron and carbon monoxide is converted to carbon dioxide.

$$Fe_2O_3 + 3CO \rightarrow 2Fe + 3CO_2$$

What happens to each of these reactants?

A Both iron(III) oxide and carbon monoxide are oxidised.

B Both iron(III) oxide and carbon monoxide are reduced.

C Iron(III) oxide is oxidised and carbon monoxide is reduced.

D Iron(III) oxide is reduced and carbon monoxide is oxidised.

© UCLES 2009

29 Which property do all metals have?

A They are hard.

B They conduct electricity.

C They form acidic oxides.

D They react with water.

30 Stainless steel is an alloy of iron and other metals. It is strong and does not rust but it costs much more than normal steel.

What is **not** made from stainless steel?

A cutlery

B pipes in a chemical factory

C railway lines

D saucepans

31 The table gives information about three different metals G, H and J.

metal	does it react with	
	water	steam
G	✗	✗
H	✓	✓
J	✗	✓

key

✓ = does react

✗ = does not react

What is the order of reactivity of these metals?

	most reactive →		least reactive
A	G	H	J
B	H	G	J
C	H	J	G
D	J	H	G

32

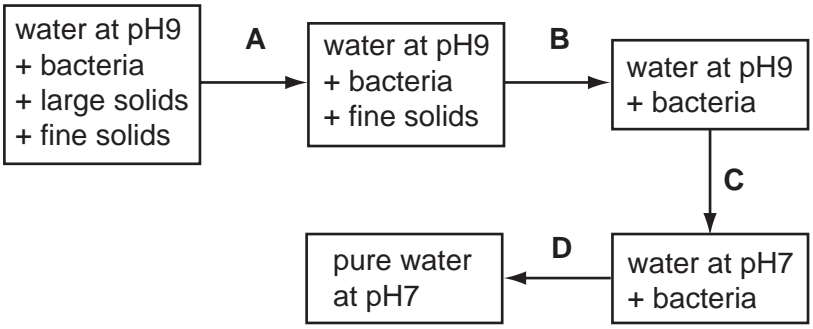

The diagram shows stages in the purification of water.

Which stage uses chlorine?

33 Which statements are correct?

1 Carbon monoxide is responsible for the production of ‘acid rain’.

2 Oxides of nitrogen are present in car exhausts.

3 Sulfur dioxide can be produced by the combustion of fossil fuels.

A 1 and 2 only

B 1 and 3 only

C 2 and 3 only

D 1, 2 and 3

34 Substance K reacts with sodium carbonate to form a gas.

The gas turns limewater cloudy.

What is substance K and which process takes place in the reaction?

	K	process
A	ethanol	combustion
B	ethanol	neutralisation
C	hydrochloric acid	combustion
D	hydrochloric acid	neutralisation

© UCLES 2009

35

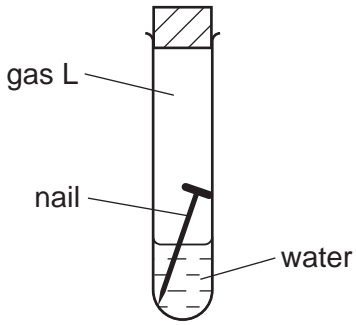

An iron nail is placed in a closed test-tube, containing gas L.

The nail rusts.

What is gas L?

A carbon dioxide

B hydrogen

C nitrogen

D oxygen

36 A compound has the formula $CH_3CH_2CH{=}CH_2$.

Which row in the table shows the type of compound and the colour change when aqueous bromine is added?

	type of compound	colour change
A	saturated	brown to colourless
B	saturated	colourless to brown
C	unsaturated	brown to colourless
D	unsaturated	colourless to brown

37 Which element is **not** added to a fertiliser?

A aluminium

B nitrogen

C phosphorus

D potassium

38

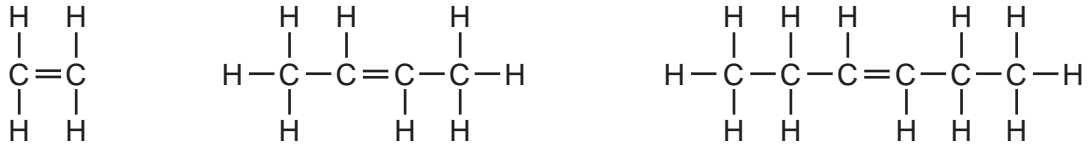

The structures of three compounds are shown.

Why do these substances all belong to the same homologous series?

A They all contain an even number of carbon atoms.

B They all contain the same functional group.

C They are all hydrocarbons.

D They are all saturated.

39 Which bond is **not** in a molecule of ethanoic acid?

A C–O **B** C=O **C** C=C **D** O–H

40

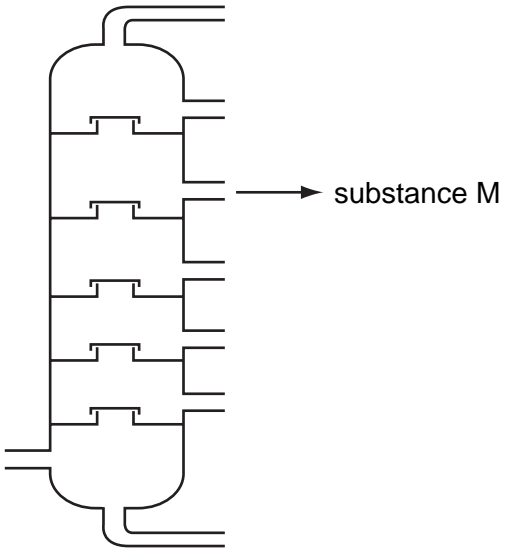

The diagram shows an industrial process. Substance M is one of the substances produced by this process and is used as aircraft fuel.

What is this process and what is substance M?

	process	substance M
A	fractional distillation	paraffin
B	fractional distillation	petrol
C	thermal decomposition	paraffin
D	thermal decomposition	petrol

BLANK PAGE

DATA SHEET
The Periodic Table of the Elements

Group I	Group II											Group III	Group IV	Group V	Group VI	Group VII	Group 0
							1 **H** Hydrogen 1										4 **He** Helium 2
7 **Li** Lithium 3	9 **Be** Beryllium 4											11 **B** Boron 5	12 **C** Carbon 6	14 **N** Nitrogen 7	16 **O** Oxygen 8	19 **F** Fluorine 9	20 **Ne** Neon 10
23 **Na** Sodium 11	24 **Mg** Magnesium 12											27 **Al** Aluminium 13	28 **Si** Silicon 14	31 **P** Phosphorus 15	32 **S** Sulfur 16	35.5 **Cl** Chlorine 17	40 **Ar** Argon 18
39 **K** Potassium 19	40 **Ca** Calcium 20	45 **Sc** Scandium 21	48 **Ti** Titanium 22	51 **V** Vanadium 23	52 **Cr** Chromium 24	55 **Mn** Manganese 25	56 **Fe** Iron 26	59 **Co** Cobalt 27	59 **Ni** Nickel 28	64 **Cu** Copper 29	65 **Zn** Zinc 30	70 **Ga** Gallium 31	73 **Ge** Germanium 32	75 **As** Arsenic 33	79 **Se** Selenium 34	80 **Br** Bromine 35	84 **Kr** Krypton 36
85 **Rb** Rubidium 37	88 **Sr** Strontium 38	89 **Y** Yttrium 39	91 **Zr** Zirconium 40	93 **Nb** Niobium 41	96 **Mo** Molybdenum 42	**Tc** Technetium 43	101 **Ru** Ruthenium 44	103 **Rh** Rhodium 45	106 **Pd** Palladium 46	108 **Ag** Silver 47	112 **Cd** Cadmium 48	115 **In** Indium 49	119 **Sn** Tin 50	122 **Sb** Antimony 51	128 **Te** Tellurium 52	127 **I** Iodine 53	131 **Xe** Xenon 54
133 **Cs** Caesium 55	137 **Ba** Barium 56	139 **La** Lanthanum 57 *	178 **Hf** Hafnium 72	181 **Ta** Tantalum 73	184 **W** Tungsten 74	186 **Re** Rhenium 75	190 **Os** Osmium 76	192 **Ir** Iridium 77	195 **Pt** Platinum 78	197 **Au** Gold 79	201 **Hg** Mercury 80	204 **Tl** Thallium 81	207 **Pb** Lead 82	209 **Bi** Bismuth 83	**Po** Polonium 84	**At** Astatine 85	**Rn** Radon 86
Fr Francium 87	226 **Ra** Radium 88	227 **Ac** Actinium 89 †															

140 **Ce** Cerium 58	141 **Pr** Praseodymium 59	144 **Nd** Neodymium 60	**Pm** Promethium 61	150 **Sm** Samarium 62	152 **Eu** Europium 63	157 **Gd** Gadolinium 64	159 **Tb** Terbium 65	162 **Dy** Dysprosium 66	165 **Ho** Holmium 67	167 **Er** Erbium 68	169 **Tm** Thulium 69	173 **Yb** Ytterbium 70	175 **Lu** Lutetium 71
232 **Th** Thorium 90	**Pa** Protactinium 91	238 **U** Uranium 92	**Np** Neptunium 93	**Pu** Plutonium 94	**Am** Americium 95	**Cm** Curium 96	**Bk** Berkelium 97	**Cf** Californium 98	**Es** Einsteinium 99	**Fm** Fermium 100	**Md** Mendelevium 101	**No** Nobelium 102	**Lr** Lawrencium 103

*58-71 Lanthanoid series
†90-103 Actinoid series

Key

a	
X	a = relative atomic mass
	X = atomic symbol
b	b = proton (atomic) number

The volume of one mole of any gas is 24 dm^3 at room temperature and pressure (r.t.p.).

Permission to reproduce items where third-party owned material protected by copyright is included has been sought and cleared where possible. Every reasonable effort has been made by the publisher (UCLES) to trace copyright holders, but if any items requiring clearance have unwittingly been included, the publisher will be pleased to make amends at the earliest possible opportunity.

University of Cambridge International Examinations is part of the Cambridge Assessment Group. Cambridge Assessment is the brand name of University of Cambridge Local Examinations Syndicate (UCLES), which is itself a department of the University of Cambridge.