Cambridge Primary Checkpoint

Cambridge International Examinations
Cambridge Primary Checkpoint

CANDIDATE NAME	

CENTRE NUMBER						CANDIDATE NUMBER				

4199604016

MATHEMATICS **0845/02**

Paper 2 **April 2018**

45 minutes

Candidates answer on the Question Paper.

Additional Materials: Pen, Pencil, Ruler, Protractor, Calculator, Tracing paper (optional)

READ THESE INSTRUCTIONS FIRST

Write your Centre number, candidate number and name in the spaces at the top of this page.
Write in dark blue or black pen.

DO **NOT** WRITE IN ANY BARCODES.

Answer **all** questions.

The number of marks is given in brackets [ ] at the end of each question or part question.
You should show all your working in the booklet.
The total number of marks for this paper is 40.

This document consists of **16** printed pages.

© UCLES 2018

CAMBRIDGE International Examinations

Assembled by N.S. *117/745*

1 Write four thousand and seventy six in figures.

..... [1]

2

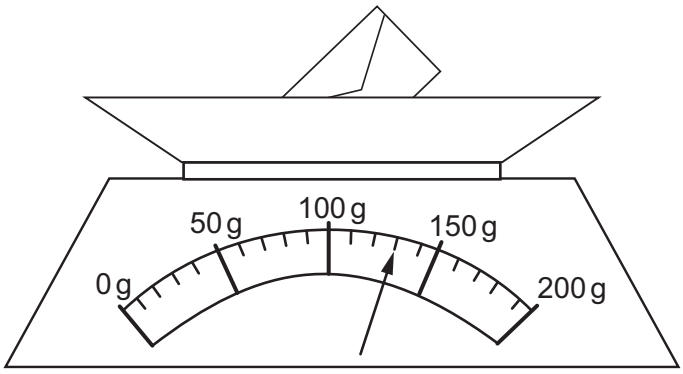

Here are some scales which show the mass of a letter.

What is the mass of the letter?

..... g [1]

3 Here are some number cards.

10	20	40	50	70

Use each card once to make each side of the diagram total 120

60		
		80
		30

[2]

4 Here are some statements about odd and even numbers.

Join each statement to the correct answer.
One has been done for you.

even + even	even
even − odd	
odd + even	odd
odd − odd	

[1]

5 Here are four digit cards.

2	3	4	5

Use two of these cards to make a fraction equivalent to 0.5

$$\frac{\square}{\square}$$

[1]

6 Class 4 did a survey of the different ways students come to school.
Here are the results.

Week 1

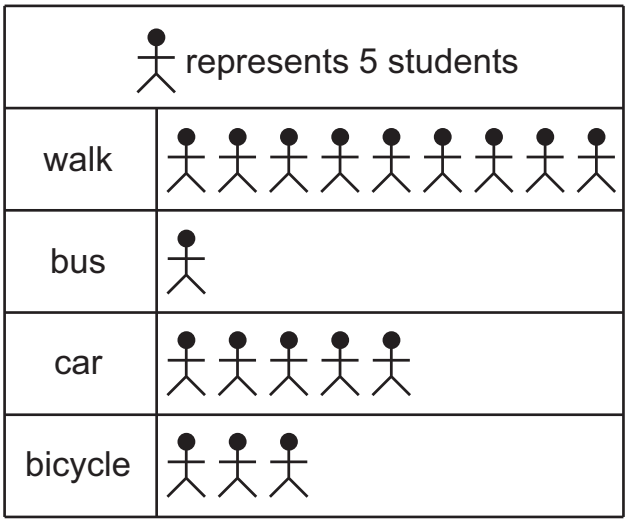

Week 2

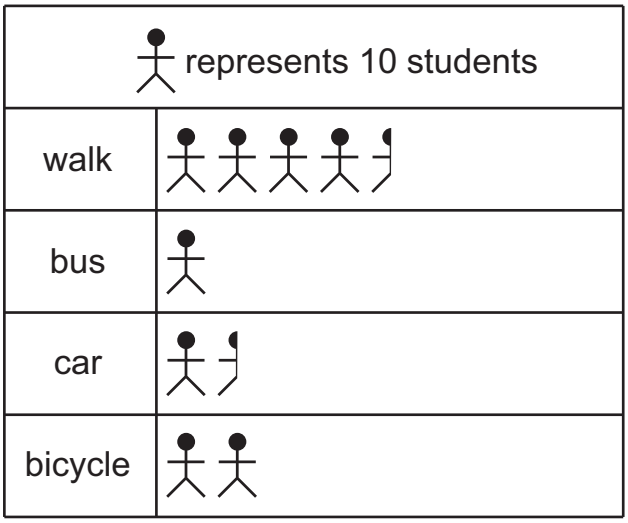

(a) How many students walked to school in week 2?

.....students [1]

(b)

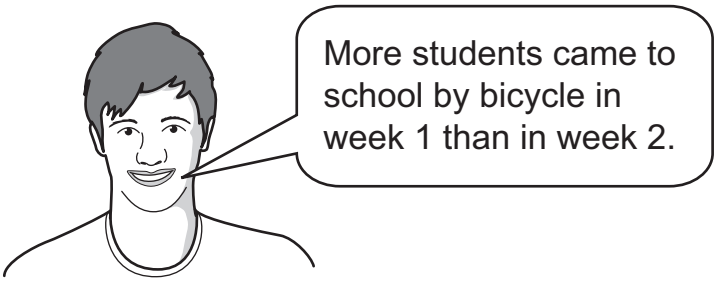

Rajiv says,

Explain why he is wrong.

.....

..... [1]

7 Look at the number triangle.
The number in the square is the total of the numbers in the circles on either side.

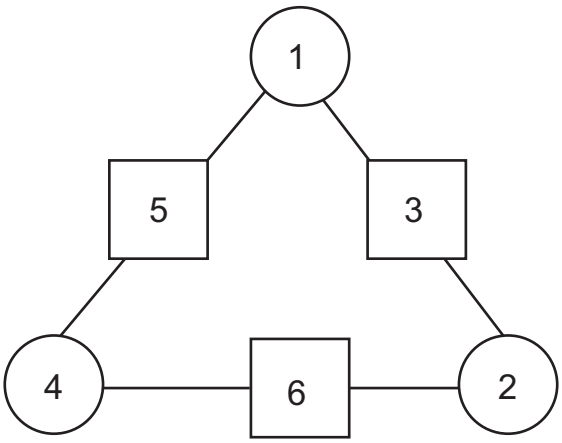

Complete this number triangle using the same rule.

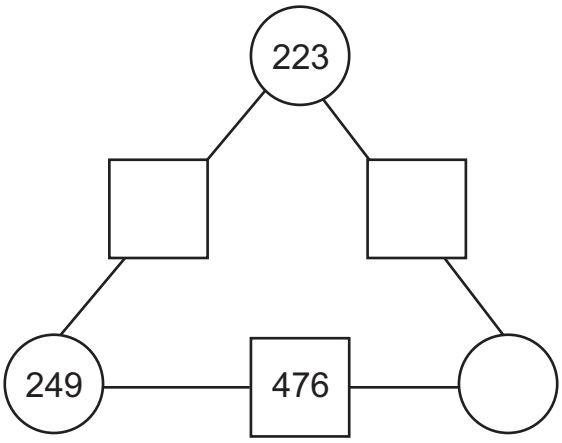

[1]

8

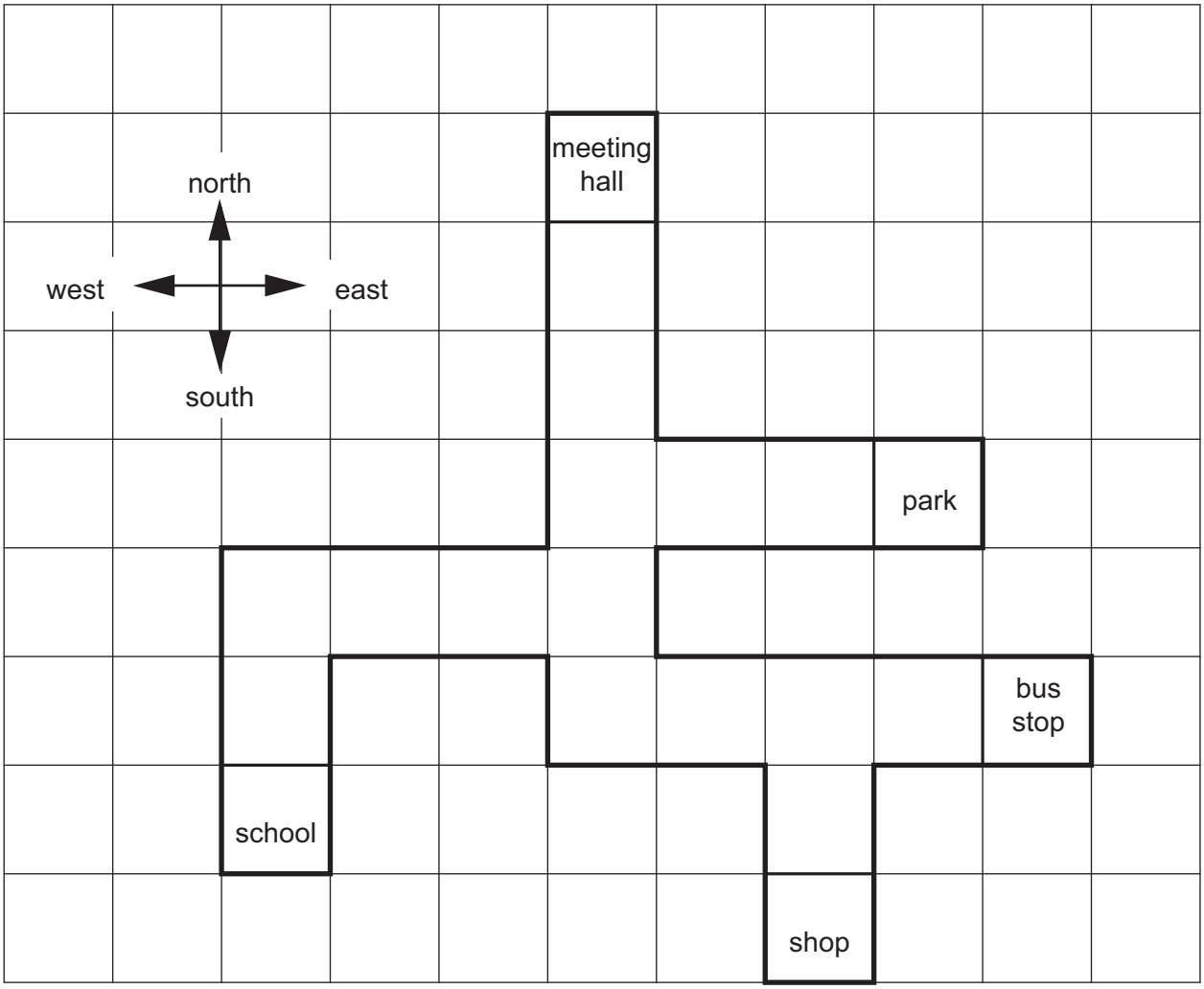

Here is a plan of a village.

Complete the instructions to show how to get from the school **into** the park.

2 north

.....

.....

.....

[1]

9 Students from Class 5 record the temperature during the day at school.
Here are their results.

Time	**Temperature (°C)**
09:00	7
10:00	10
11:00	13
12:00	15
13:00	20
14:00	18

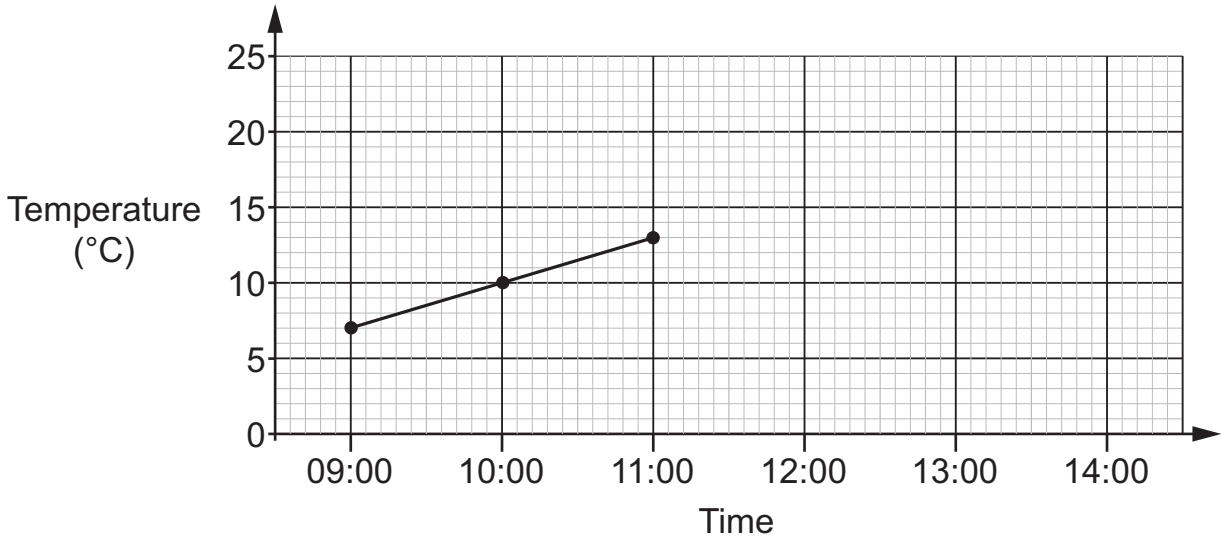

The temperatures are plotted on this line graph.

Complete the graph. [2]

10 Draw a ring around all of the square numbers in this list.

8 16 20 36 45 54 64 70

[1]

11 Round the answer to each of these calculations to the nearest **whole** number.

	To the nearest whole number
24.6 × 8	
348 ÷ 7.5	
5091.5 ÷ 17	
471.9 × 9.1	

[2]

12

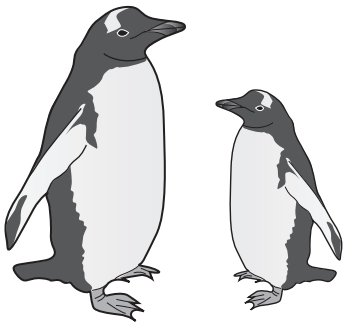

Aiko feeds penguins at the zoo.

For every 5 fish a mother penguin is fed, a baby penguin is fed 2 fish.
Aiko feeds the mother penguin 20 fish.

How many fish does Aiko feed to the baby?

.....fish [1]

13

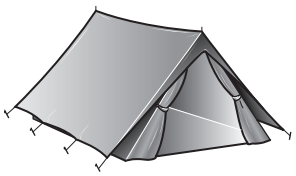

74 boys sleep in tents at camp.
Each tent holds 9 boys.

How many tents are needed?

..... tents [1]

14 A piece of string is 1650 cm long.
It is cut into two unequal pieces.
One piece is 150 cm longer than the other.

How long is the smaller piece?

..... cm [1]

15 **(a)** Change 33.4 metres to centimetres.

..... cm [1]

(b) Change 33.4 centimetres to metres.

..... m [1]

16

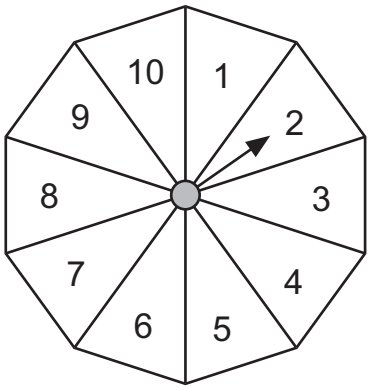

The diagram shows a fair spinner with 10 equal-sized sections.
Each section is labelled with a number from 1 to 10

Anastasia spins the spinner.

(a) Tick (✓) the word that describes the probability of each event.

Anastasia spins a number smaller than 8

Impossible ☐ Unlikely ☐ Even chance ☐

Likely ☐ Certain ☐

Anastasia spins a number that is a multiple of 12

Impossible ☐ Unlikely ☐ Even chance ☐

Likely ☐ Certain ☐

[1]

(b) Give an example of an event connected with this spinner that has an **even chance** of happening.

..... [1]

17 Match the fractions with the equivalent percentages.
One has been done for you.

$\frac{2}{10}$	50%
$\frac{1}{2}$	20%
	25%
$\frac{68}{100}$	75%
$\frac{3}{4}$	68%

[1]

18 These calculations show the factors of 10

$$1 \times 10 = 10$$
$$2 \times 5 = 10$$

Write calculations to show the factors of 42

[2]

19 Complete the following.

$40 \times 50 = \boxed{} \times 100$

$300 \times 60 = 200 \times \boxed{}$

[1]

20 Here are two 1 cm dotty grids.

(a)

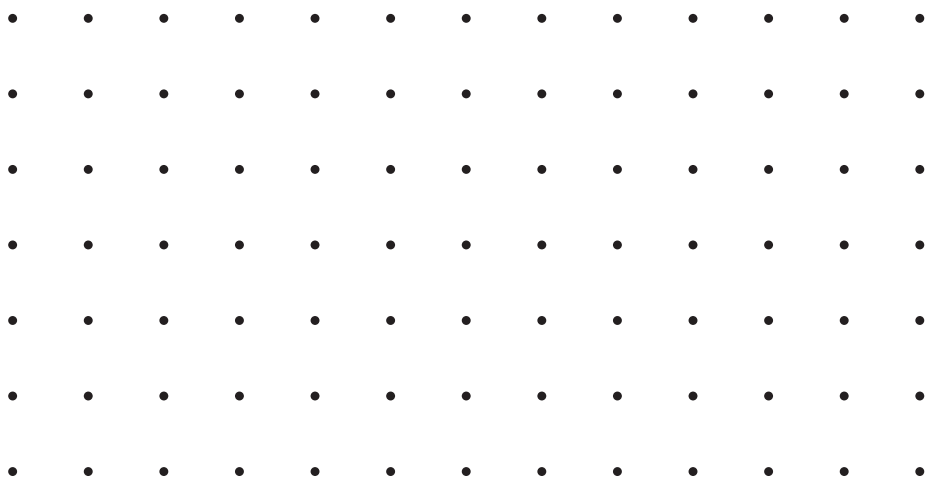

Join dots to draw a rectangle with perimeter 12 cm.

[1]

(b)

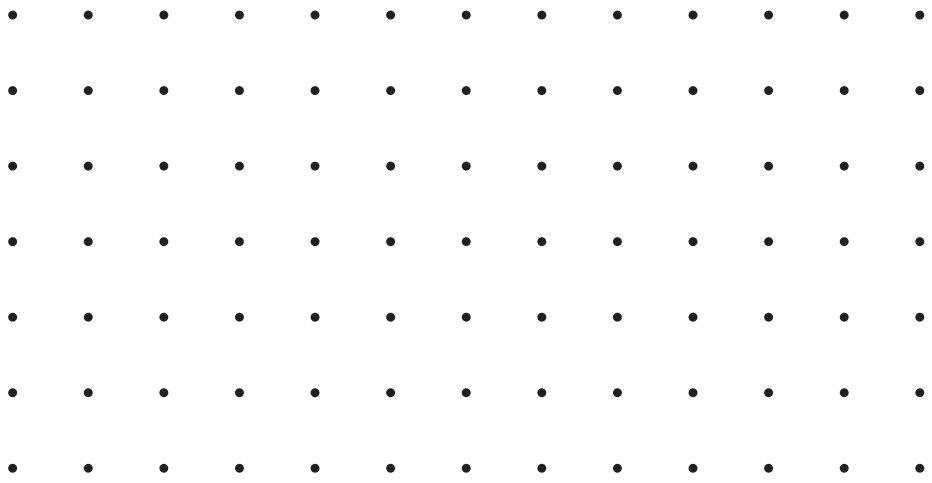

Join dots to draw a rectangle with an area of 12 cm^2

[1]

21

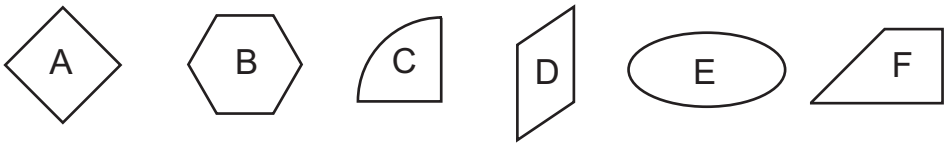

Here are six shapes.

Write the letters of the shapes in the correct place on the Carroll diagram.
One has been done for you.

	polygon	not a polygon
has right angles	A	
does not have right angles		

[2]

22 A single ticket for a journey costs $1.25
25 single tickets can be bought in a book for $27
Lily makes 25 journeys.

How much does Lily save by using a book of tickets?
Show your working.

$ ..... [2]

23 Here is a recipe for onion soup.

Onion soup **Serves 4**
40 g butter
2 large onions
850 ml stock
3 teaspoons flour

Oliver makes soup for 6 people.

Show how he changes the recipe.

Onion soup **Serves 6**
..... g butter
..... large onions
..... ml stock
..... teaspoons flour

[2]

24 A mango costs \$1.50
An apple costs $\frac{3}{10}$ of the cost of a mango.

What is the cost of 2 mangos and 5 apples?
Show your working.

\$ ..... [2]

25 Look at these signs.

< > =

Write one of the signs in each box to complete these statements.

20 ÷ 5 ☐ $\frac{1}{4}$

0.3 ☐ $\frac{1}{3}$

[1]

26 Here is a grid of numbers.

19	18	9	13
17	15	6	4
7	3	11	12
20	1	2	5

Draw a path between the two shaded numbers passing only through prime numbers.

You may not move diagonally. [1]

27 Put brackets into this calculation to make it correct.

$$6 \times 1.5 + 4.9 \times 4 = 55.6$$

[1]

28 Four children take part in a swimming relay race.

The table shows their times in the race.

Name	**Time taken (seconds)**
Manjit	92.4
Pierre	86.7
Safia	85.1
Chen	91.8

Work out the **total** time taken by the team in minutes and seconds.

..... minutes ..... seconds [1]

Permission to reproduce items where third-party owned material protected by copyright is included has been sought and cleared where possible. Every reasonable effort has been made by the publisher (UCLES) to trace copyright holders, but if any items requiring clearance have unwittingly been included, the publisher will be pleased to make amends at the earliest possible opportunity.

To avoid the issue of disclosure of answer-related information to candidates, all copyright acknowledgements are reproduced online in the Cambridge International Examinations Copyright Acknowledgements Booklet. This is produced for each series of examinations and is freely available to download at www.cie.org.uk after the live examination series.

Cambridge International Examinations is part of the Cambridge Assessment Group. Cambridge Assessment is the brand name of University of Cambridge Local Examinations Syndicate (UCLES), which is itself a department of the University of Cambridge.

© UCLES 2018