Centre Number	Candidate Number	Name

UNIVERSITY OF CAMBRIDGE INTERNATIONAL EXAMINATIONS
International General Certificate of Secondary Education

CHEMISTRY **0620/06**

Paper 6 Alternative to Practical

October/November 2006

1 hour

Candidates answer on the Question Paper.
No additional materials required.

READ THESE INSTRUCTIONS FIRST

Write your name, Centre number and candidate number at the top of this page.
Write in dark blue or black pen in the spaces provided on the Question Paper.
You may use a pencil for any diagrams, graphs or rough working.
Do not use staples, paper clips, highlighters, glue or correction fluid.

Answer **all** questions.
The number of marks is given in brackets [ ] at the end of each question or part question.

For Examiners Use	
1	
2	
3	
4	
5	
6	
Total	

This document consists of **13** printed pages and **3** blank pages.

© UCLES 2006
UNIVERSITY of CAMBRIDGE International Examinations
[Turn over

1

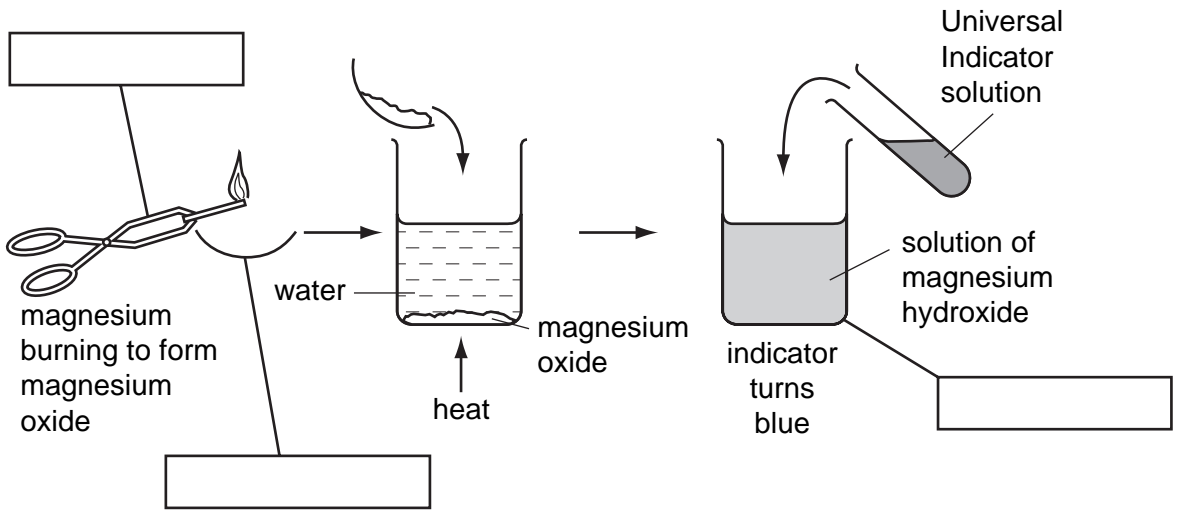

The diagram shows the formation of a solution of magnesium hydroxide from magnesium.

(a) Complete the empty boxes to name the pieces of apparatus. [3]

(b) What type of chemical reaction is the burning of magnesium?

..... [1]

(c) Suggest a pH for the solution of magnesium hydroxide.

..... [1]

2

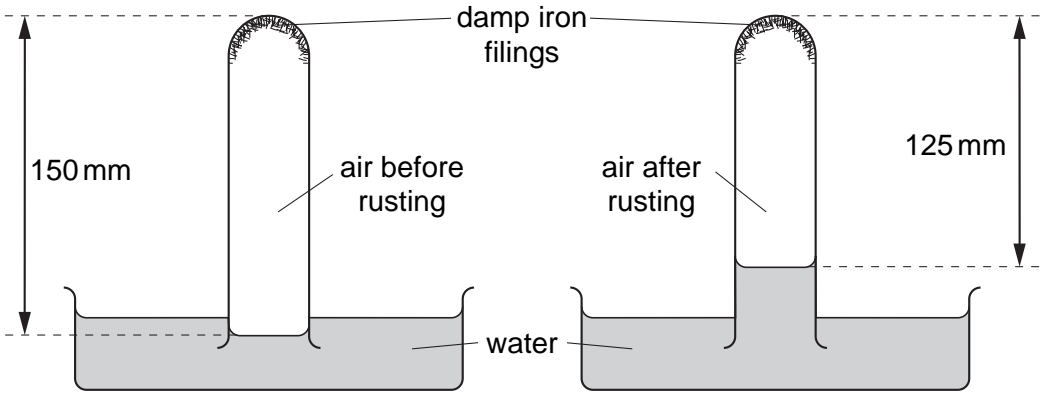

The diagram shows the rusting of a sample of iron filings.

(a) What colour are the rusty filings?

..... [1]

(b) Why does the water rise up the tube after rusting?

..... [1]

(c) Calculate the percentage of air used in the rusting of the iron.

.....

..... [2]

(d) How would the results differ if pure oxygen was in the tube instead of air before rusting?

..... [1]

For Examiner's Use

3

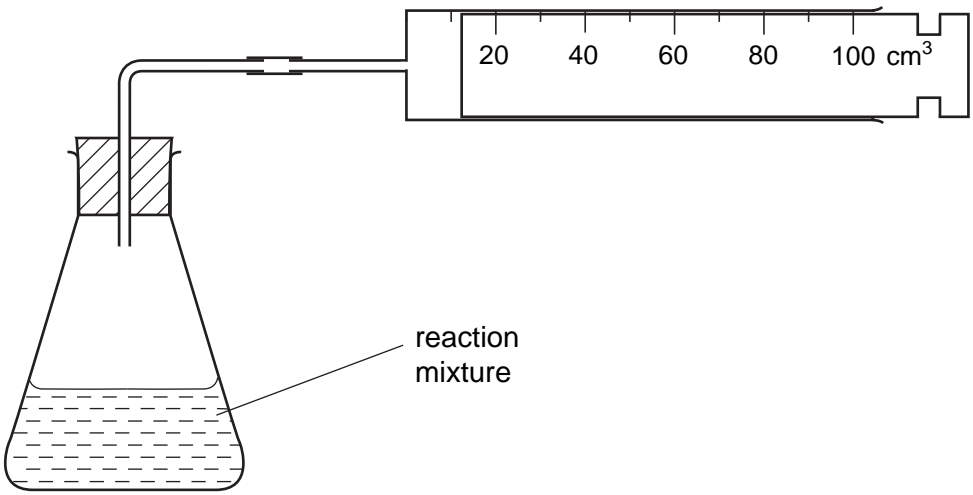

An investigation into the reaction of calcium with water was carried out using the apparatus below. The temperature of the water increased during the experiment.

The volume of hydrogen collected at one minute intervals was measured. Use the diagrams to record the volumes in the table.

time / minutes	syringe diagram	volume of gas / cm^3
0	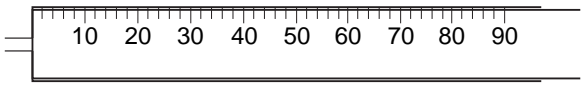	
1	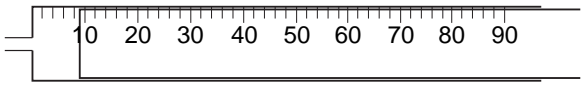	
2	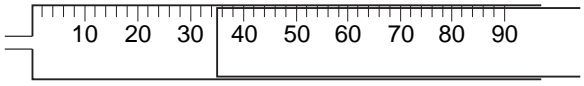	
3	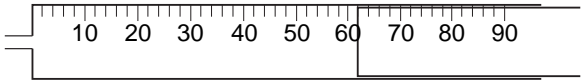	
4	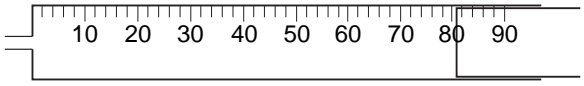	
5	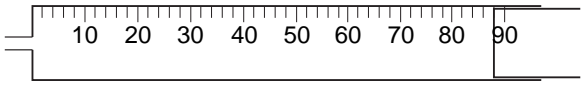	
6	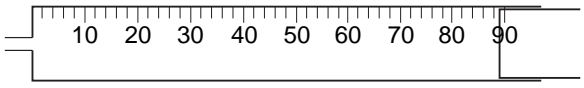	

[2]

© UCLES 2006

For Examiner's Use

(a)

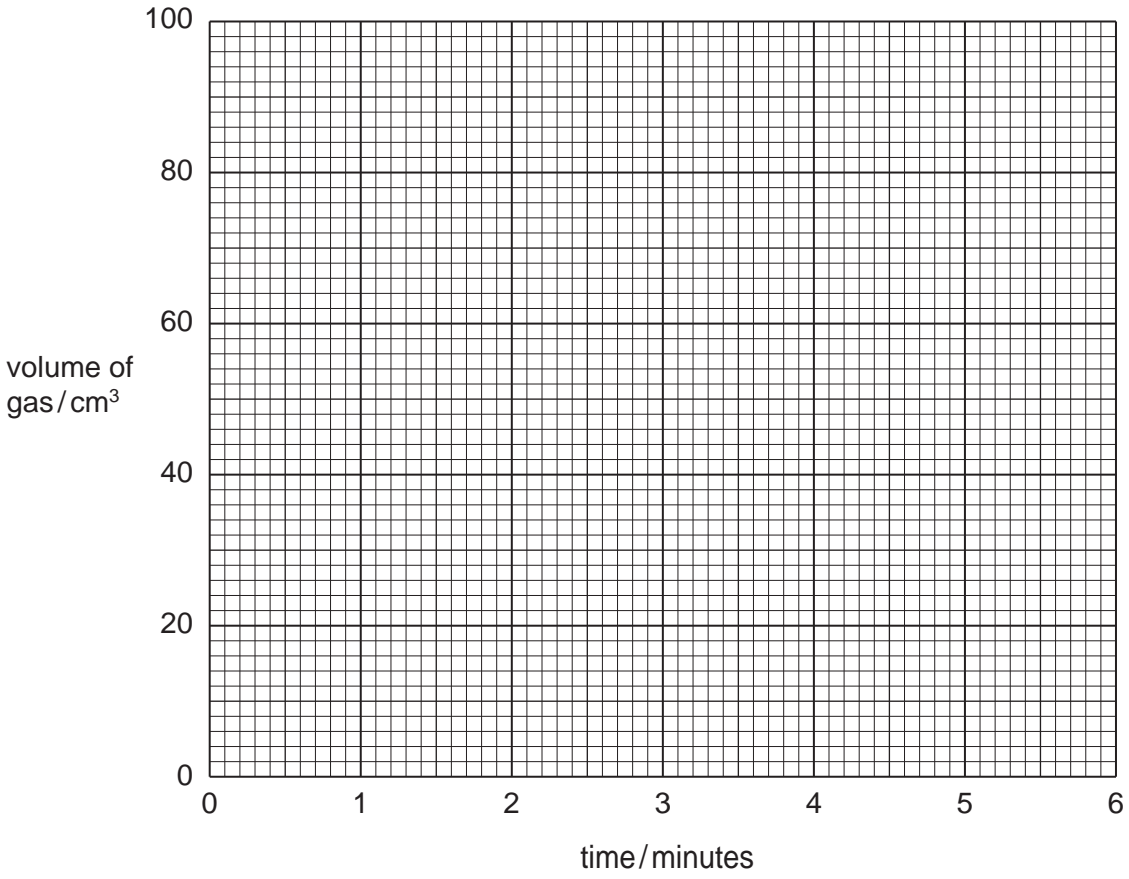

Plot the results on the grid. Join **all** of the results with a smooth curve.

[3]

(b) What type of chemical reaction occurs when calcium reacts with cold water?

..... [1]

(c) **(i)** Use the graph to describe how the speed of this reaction changes during the six minutes.

.....

..... [2]

(ii) Explain possible reasons for the changes in **(c)(i)**.

.....

.....

..... [2]

For Examiner's Use

4 An investigation was carried out into the reactions of aqueous copper(II) sulphate with magnesium, iron and zinc.

Experiment 1

By using a measuring cylinder, 5 cm^3 of aqueous copper(II) sulphate was added to each of three test-tubes. The initial temperature of the solution was measured. Zinc powder was added to the first test-tube, iron powder to the second tube and magnesium powder to the third tube. The mixtures were stirred with the thermometer. All the observations were recorded and the maximum temperature reached measured.

(a) Use the thermometer diagrams to complete the results table.

Table of results

metal added	temperature of solution / °C				temperature difference / °C	observations
	initial		maximum			
zinc	30 25 20	.....	60 55 50	.....		moderate effervescence, solution paler, brown solid.
iron	30 25 20	.....	45 40 35	.....		little effervescence, brown solid.
magnesium	30 25 20	.....	75 70 65	.....		rapid effervescence, pops with lighted splint, brown solid.

[4]

(b) Use your results and observations to answer the following questions.

(i) Which metal is most reactive with aqueous copper(II) sulphate?

..... [1]

(ii) Give two reasons why you chose this metal.

1 .....

2 ..... [2]

(iii) Identify the gas given off when magnesium reacts with aqueous copper(II) sulphate.

..... [1]

© UCLES 2006

(c) The reactions of magnesium and zinc with aqueous copper(II) sulphate were investigated in more detail.

Experiment 2

By using a measuring cylinder 10 cm^3 of aqueous copper(II) sulphate was poured into a polystyrene cup. The initial temperature of the solution was measured.
A 1 g sample of magnesium powder was added to the cup and the temperature measured every 10 seconds for 1 minute.

Use the thermometer diagrams on **page 8** to complete the results table.

Experiment 3

Experiment 2 was repeated using zinc powder instead of magnesium.

Use the thermometer diagrams on **page 8** to complete the results table.

Table of results

time / seconds	temperature / °C			
	Experiment 2		Experiment 3	
0	30 25 20	.....	30 25 20	.....
10	30 25 20	.....	60 55 50	.....
20	35 30 25	.....	65 60 55	.....
30	35 30 25	.....	70 65 60	.....
40	40 35 30	.....	75 70 65	.....
50	45 40 35	.....	70 65 60	.....
60	50 45 40	.....	70 65 60	.....

[6]

© UCLES 2006

For Examiner's Use

(d)

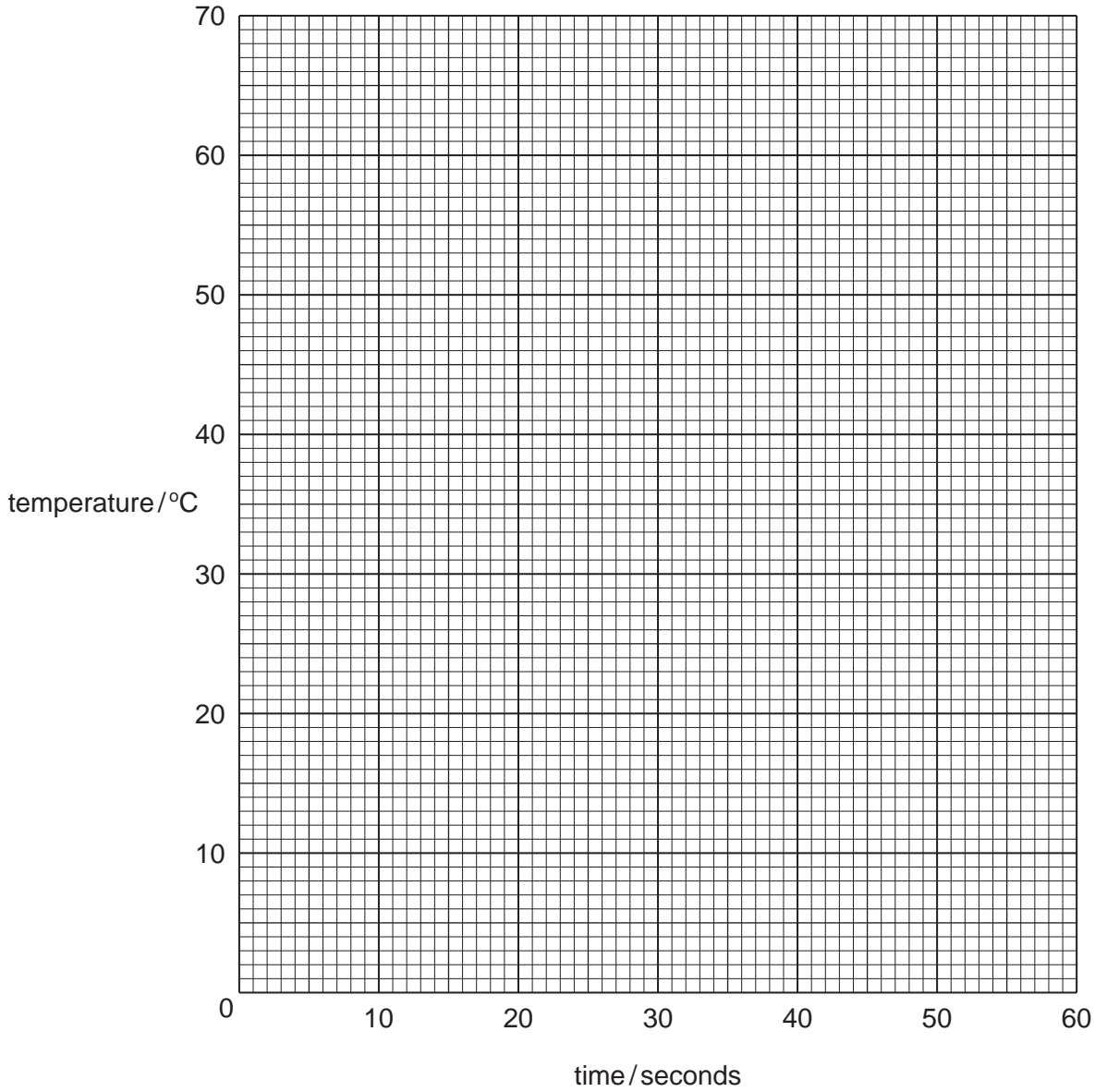

Plot the results of both Experiments on the grid below. Draw two smooth line graphs. Clearly label the graphs.

[4]

(e) **Use your graph** to estimate the temperature of the reaction mixture in Experiment 2 after 5 seconds. Indicate **clearly** on the graph how you obtained your answer.

..... [2]

(f) Sketch lines on the grid to show the predicted results if Experiment 2 were repeated using:

(i) larger pieces of magnesium;

(ii) iron powder.

Clearly label the lines. [2]

(g) Why is a polystyrene cup used instead of a glass container?

..... [1]

(h) Suggest one improvement to the method in Experiment 2.

..... [1]

© UCLES 2006

5 Two solids, **F** and **G**, were analysed. Solid **F** was an ammonium salt and solid **G** was a potassium salt.

The tests on **F** and **G** and some of the observations are in the following table.

Complete the observations in the table.

tests	observations
Solid **F** was added to distilled water and shaken to dissolve. The solution was divided into 4 equal portions in test-tubes.	
(a) (i) The pH of the first portion of the solution was tested using Universal Indicator solution.	colour orange pH 5
(ii) Aqueous sodium hydroxide was added to the second portion and heated gently. The gas given off was tested with damp litmus paper.	....[2]
(iii) To the third portion of solution, was added dilute nitric acid and then aqueous lead(II) nitrate.	white precipitate
(iv) To the fourth portion of solution, was added dilute nitric acid followed by aqueous silver nitrate.	white precipitate
(b) (i) Solid **G** was dissolved in distilled water. The solution was divided into two test-tubes.	
(ii) **(a)(iii)** was repeated using the first portion of the solution.	bright yellow precipitate
(iii) **(a)(iv)** was repeated using the second portion of the solution.	pale yellow precipitate

(c) What conclusion can be drawn from test **(a)(i)**?

..... [2]

(d) Name the gas given off in **(a)(ii)**.

..... [1]

(e) Identify solid **F**.

..... [1]

(f) Identify solid **G**.

..... [1]

© UCLES 2006

6

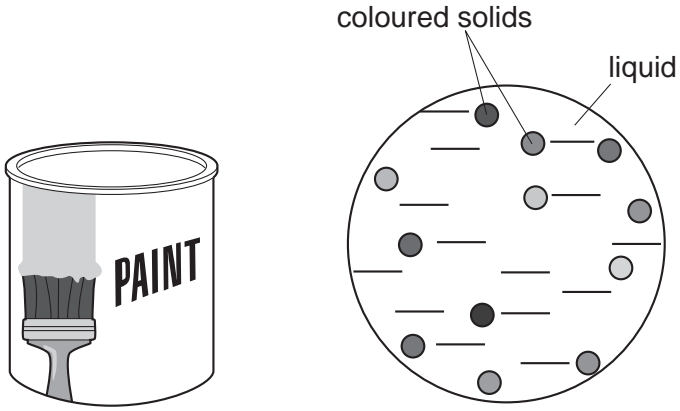

You are provided with a pot of paint as shown below.

magnified view of paint

The paint is a mixture of a liquid and a solid.
The liquid can be dissolved in water. The solids are insoluble in water but soluble in organic solvents.

(a) How can a sample of the solid be separated from the rest of the paint?

.....

.....

..... [2]

(b) How would you determine the number of coloured substances contained in the solid you separated in **(a)**?

.....

.....

.....

..... [4]

(c) The label on the paint tin states

"Touch-dry in three hours"

(i) How could you check this value?

.....

..... [2]

(ii) Suggest how you could speed up this drying process.

..... [1]

© UCLES 2006

BLANK PAGE

BLANK PAGE

BLANK PAGE

Permission to reproduce items where third-party owned material protected by copyright is included has been sought and cleared where possible. Every reasonable effort has been made by the publisher (UCLES) to trace copyright holders, but if any items requiring clearance have unwittingly been included, the publisher will be pleased to make amends at the earliest possible opportunity.

University of Cambridge International Examinations is part of the University of Cambridge Local Examinations Syndicate (UCLES), which is itself a department of the University of Cambridge.