UNIVERSITY OF CAMBRIDGE INTERNATIONAL EXAMINATIONS
International General Certificate of Secondary Education

COMBINED SCIENCE **0653/11**

Paper 1 Multiple Choice **October/November 2011**

45 minutes

Additional Materials: Multiple Choice Answer Sheet
Soft clean eraser
Soft pencil (type B or HB is recommended)

READ THESE INSTRUCTIONS FIRST

Write in soft pencil.
Do not use staples, paper clips, highlighters, glue or correction fluid.
Write your name, Centre number and candidate number on the Answer Sheet in the spaces provided unless this has been done for you.

There are **forty** questions on this paper. Answer **all** questions. For each question there are four possible answers **A**, **B**, **C** and **D**.
Choose the **one** you consider correct and record your choice in **soft pencil** on the separate Answer Sheet.

Read the instructions on the Answer Sheet very carefully.

Each correct answer will score one mark. A mark will not be deducted for a wrong answer.
Any rough working should be done in this booklet.
A copy of the Periodic Table is printed on page 16.

This document consists of **14** printed pages and **2** blank pages.

© UCLES 2011

1 Which parts of a cell control its activities and control what enters and leaves it?

	controls cell's activities	controls what enters and leaves the cell
A	chloroplast	cell surface membrane
B	chloroplast	cell wall
C	nucleus	cell surface membrane
D	nucleus	cell wall

2 Which part of a plant cell is made of cellulose?

A cell membrane

B cell wall

C chloroplast

D nucleus

3

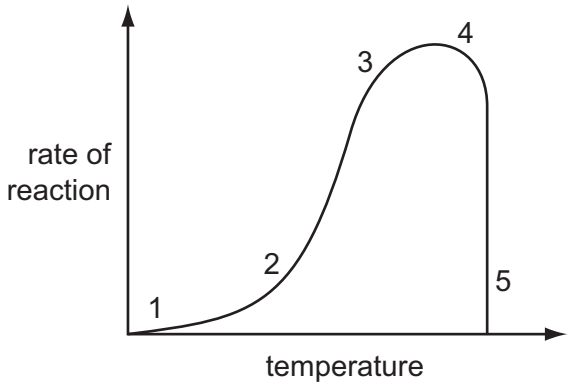

The graph shows the effect of temperature on the rate of an enzyme-controlled reaction.

Where on the graph has all the enzyme been denatured?

A 1 **B** 2 and 3 **C** 3 and 4 **D** 5

4 Which leaf tissue has specialised cells that surround stomata?

A epidermis

B palisade mesophyll

C phloem

D xylem

5 What happens during digestion?

	large pieces of food are broken into small pieces	large molecules are broken into small molecules
A	✓	✓
B	✓	✗
C	✗	✓
D	✗	✗

6 Oxygenated blood returns to the heart from the lungs in vessel X and leaves the heart to circulate around the body in vessel Y.

What are X and Y?

	X	Y
A	aorta	pulmonary vein
B	pulmonary artery	vena cava
C	pulmonary vein	aorta
D	vena cava	pulmonary artery

7 When a leaf is photosynthesising, in which direction do gases diffuse through the stomata?

	carbon dioxide	oxygen
A	in	in
B	in	out
C	out	in
D	out	out

8 The table shows the level of alcohol in a person's blood after drinking two litres of beer.

time after drinking beer (hours)	alcohol in the blood (grams / dm^3)
1	7
2	5
3	3
4	0

How long will it be (in hours) before the person's reaction time returns to normal?

A 0 to 1 **B** 1 to 2 **C** 2 to 3 **D** 3 to 4

9 Which method of family planning is also likely to reduce the risk of the spread of syphilis?

A condom

B intra-uterine device (IUD)

C pill

D sterilisation

10 A species of animal reproduces both sexually and asexually.

Which offspring will be clones?

	offspring from sexual reproduction	offspring from asexual reproduction
A	✓	✓
B	✓	✗
C	✗	✓
D	✗	✗

11 Albino humans cannot make any pigment in their skin.

A pale-skinned student, who is **not** an albino, sits in the sun on a number of days. The student's skin becomes suntanned (darker).

What causes this suntanning to happen?

A the environment and the student's albino alleles

B the environment and the student's non-albino alleles

C the environment only

D the student's genes only

12

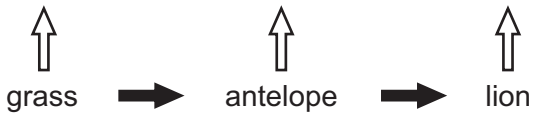

The diagram shows a food chain.

Which types of energy are represented by the black arrows and by the white arrows?

	black arrows	white arrows
A	chemical	heat
B	chemical	light
C	heat	chemical
D	light	chemical

13 Which process reduces soil erosion on hilly ground?

A cutting down the trees

B increasing the number of grazing animals

C ploughing up and down the hilly ground

D terracing the hilly ground

14 Element X has a nucleon number of 40.

The electron arrangement of element X is 2,8,8.

Which statements about element X are correct?

1 It has 40 neutrons in its nucleus.

2 It has 2 electrons in its outer shell.

3 It is unreactive.

4 It is in Group 0 of the Periodic Table.

A 1 and 2 **B** 1 and 3 **C** 2 and 4 **D** 3 and 4

15

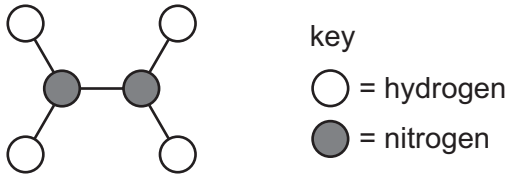

A model of a molecule is shown.

Which description and formula are correct for this molecule?

	description	formula
A	compound	NH_2
B	compound	N_2H_4
C	mixture	NH_2
D	mixture	N_2H_4

16

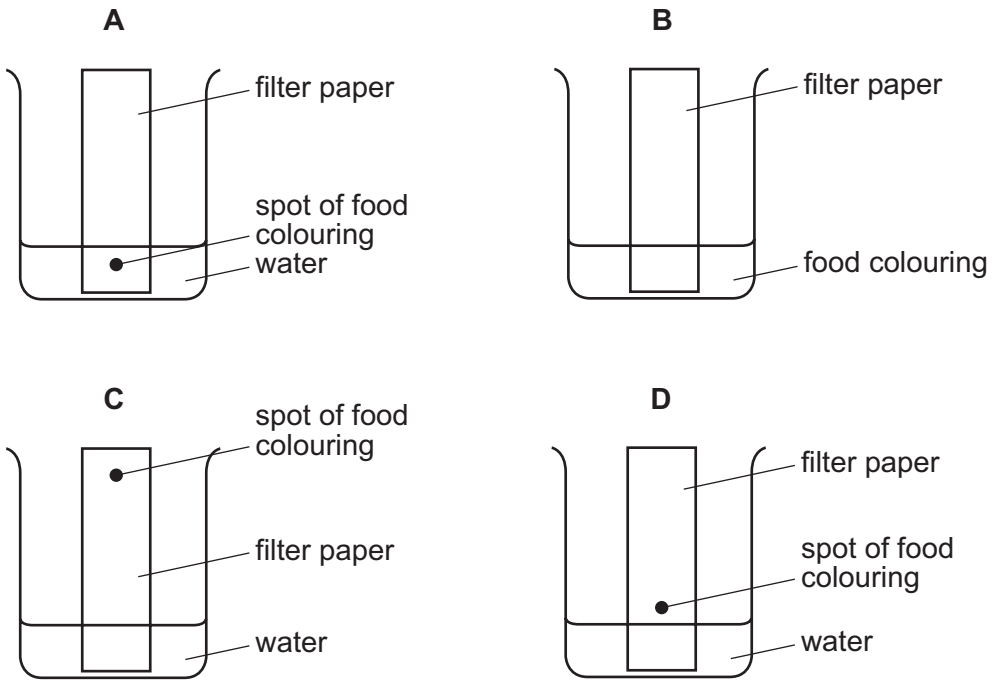

Which diagram shows how a mixture of dyes in a food colouring are separated?

17 Which equation is correctly balanced?

A $2Al + 3Cl_2 \rightarrow 2AlCl_3$

B $Fe_2O_3 + 3C \rightarrow 2Fe + 3CO_2$

C $KCl + Br_2 \rightarrow KBr + Cl_2$

D $Na + H_2O \rightarrow NaOH + H_2$

18

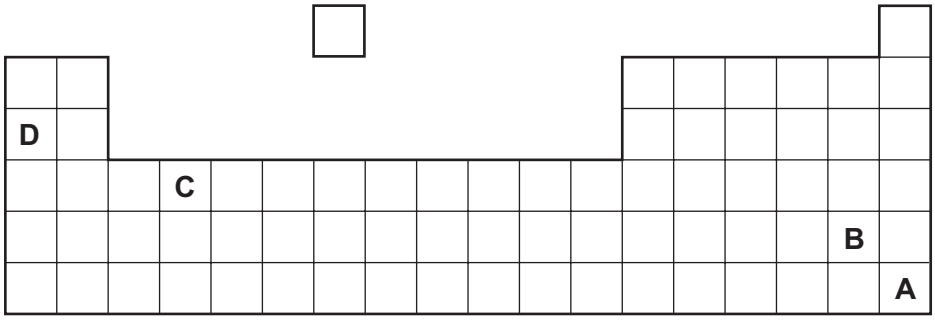

A soft metal reacts vigorously with cold water.

Which letter shows the position of this metal in the Periodic Table?

19 Which two elements do **not** form an alloy?

A carbon and sulfur

B carbon and iron

C copper and zinc

D silver and gold

20 Sulfur dioxide is formed as a pollutant when fossil fuels are burned.

Which properties does sulfur dioxide have?

	toxic	acidic	corrosive
A	✓	✓	✓
B	✓	✓	✗
C	✓	✗	✗
D	✗	✗	✗

21

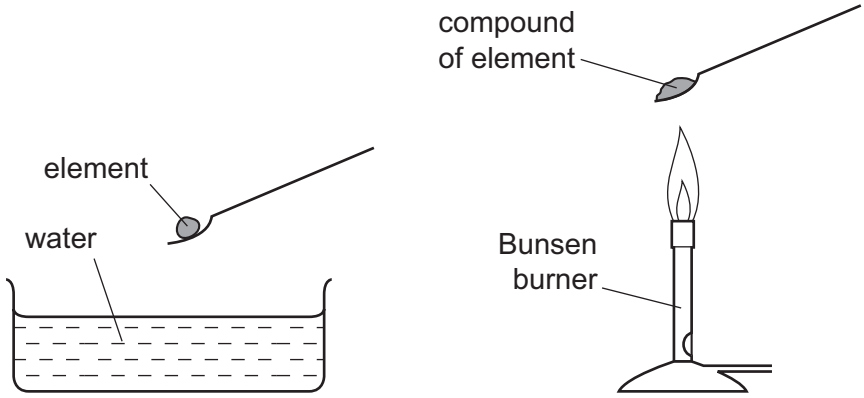

In an experiment the elements calcium, copper, potassium and sodium were separately reacted with water.

In a second experiment a flame test was carried out on compounds of each of the elements.

Which row correctly shows the reaction of the elements with water and the colour of the flame?

	element	reaction with water	colour of the flame
A	calcium	vigorous	green
B	copper	no reaction	red
C	potassium	vigorous	lilac
D	sodium	no reaction	yellow

22 When compound X is added to pure water, the pH increases.

Which formula could **not** be a correct formula for X?

A HNO_3 **B** KOH **C** NaOH **D** NH_3

23 Ethene burns as shown.

$$C_2H_4(g) + 3O_2(g) \rightarrow 2CO_2(g) + 2H_2O(l)$$

What happens to ethene in this reaction?

A decomposition

B neutralisation

C oxidation

D reduction

24

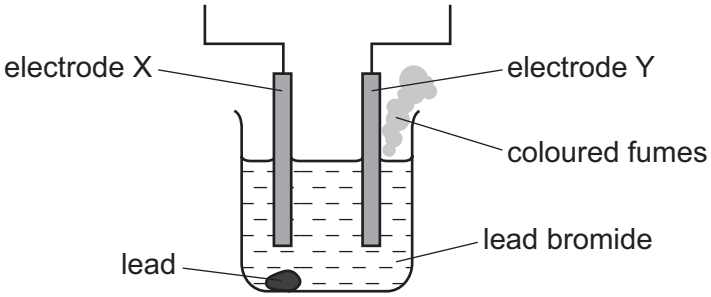

The diagram shows the electrolysis of lead(II) bromide using inert electrodes.

Lead is formed at electrode X and coloured fumes at electrode Y.

Which statement about the electrolysis of lead(II) bromide is correct?

A Electrode X is the anode.

B The colour of the fumes is brown.

C The lead(II) bromide is in aqueous solution.

D The mass of the lead(II) bromide does not change during the reaction.

25 Which change does **not** alter the rate of reaction between zinc and dilute sulfuric acid?

A addition of a catalyst

B change in concentration of the acid

C change in atmospheric pressure

D change in temperature

26

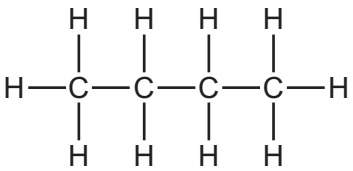

The structure of a molecule is shown.

Which term correctly describes this molecule?

A hydrocarbon

B monomer

C petroleum

D polymer

27 Many molecules of X combine to form a single molecule Y as shown in the equation.

$$n\,X \rightarrow Y$$

(n is a very large number)

Which terms best describe X and Y in this reaction?

	X	Y
A	fraction	monomer
B	monomer	fraction
C	monomer	polymer
D	polymer	fraction

28

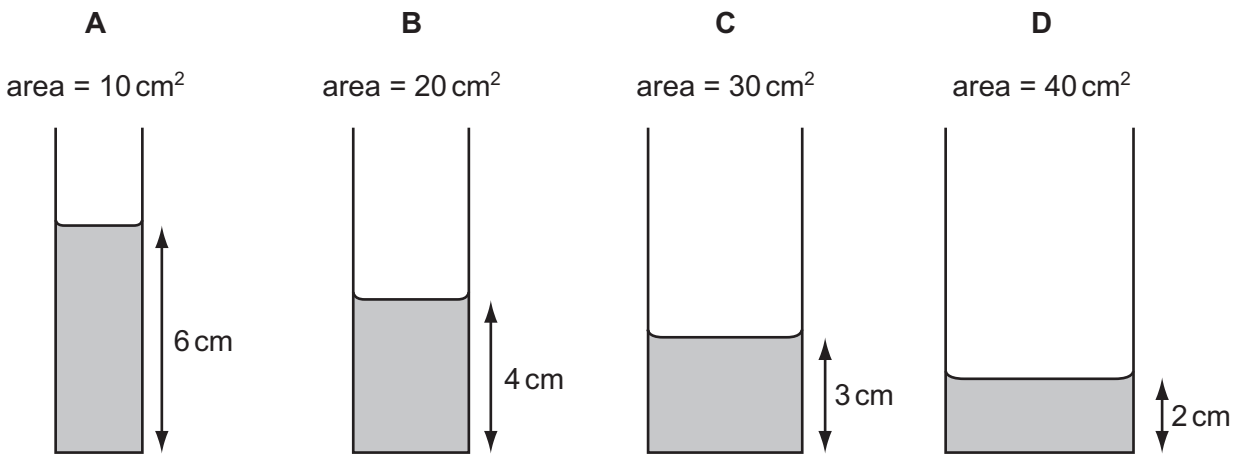

Some water is poured into four tubes of different cross-sectional areas.

Which tube holds the largest volume of water?

29 What is the meaning of the *weight* of an object?

A the density of the material from which it is made

B the force exerted on it by gravity

C the mass of the matter it contains

D the pressure it exerts on the ground

30 The table gives information about a liquid in a container.

depth of liquid	10 cm
mass of liquid	30 g
temperature of liquid	25 °C
volume of liquid	20 cm^3

What is the density of the liquid?

A 0.33 cm / g **B** 1.2 g / °C **C** 1.5 g / cm^3 **D** 3.0 g / cm

31 An object travels 6.0 km in 2 minutes.

What is its speed?

A 0.050 m / s **B** 3.0 m / s **C** 50 m / s **D** 3000 m / s

32 Which source releases energy by burning when it is used in the process of generating electricity?

A a fossil fuel

B hydroelectric

C nuclear

D solar

33 Why is a fuse used in an electric circuit in a house?

A to increase the resistance of the circuit

B to keep the power used to a minimum value

C to prevent a short circuit from occurring

D to stop the cables overheating

34

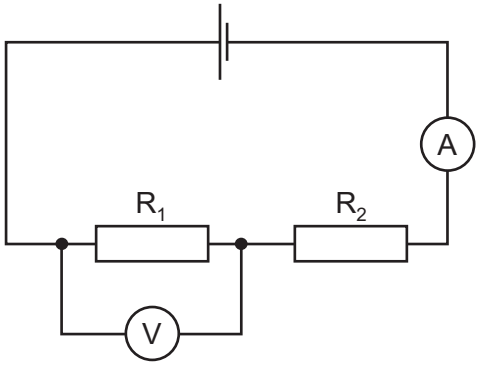

diagram 1

Diagram 1 shows two identical resistors R_1 and R_2 connected in series in a circuit.

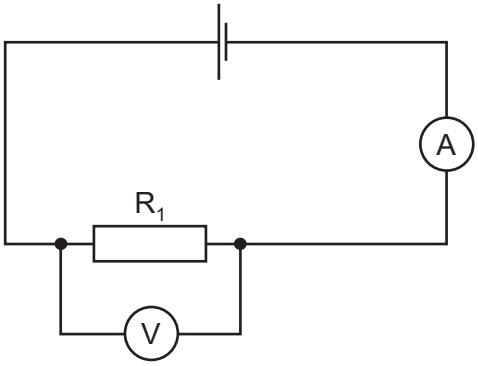

diagram 2

R_2 is then removed, as shown in diagram 2.

How do the readings on the ammeter and the voltmeter change when R_2 is removed?

	ammeter	voltmeter
A	decreases	decreases
B	decreases	increases
C	increases	decreases
D	increases	increases

35 Which row shows two of the essential items used in the construction of a transformer?

	iron core	permanent magnet	primary coil	slip rings
A	✓	✓		
B	✓		✓	
C		✓		✓
D			✓	✓

36 When flying, some birds use warm air currents to gain height.

What is the cause of these currents?

A conduction

B convection

C evaporation

D radiation

37 Which is the best description of a wave that is a quiet, high-pitched sound?

A large amplitude and high frequency.

B large amplitude and low frequency.

C small amplitude and high frequency.

D small amplitude and low frequency.

38

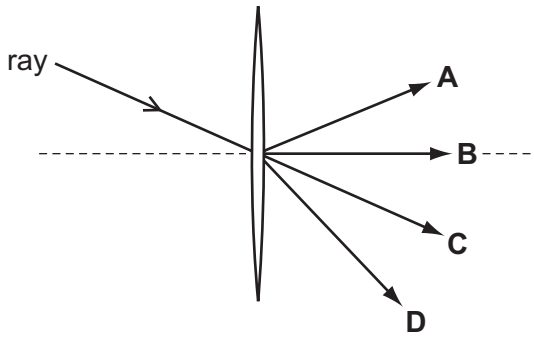

A ray of light passes through the centre of a thin converging lens.

In which direction does the ray leave the lens?

39

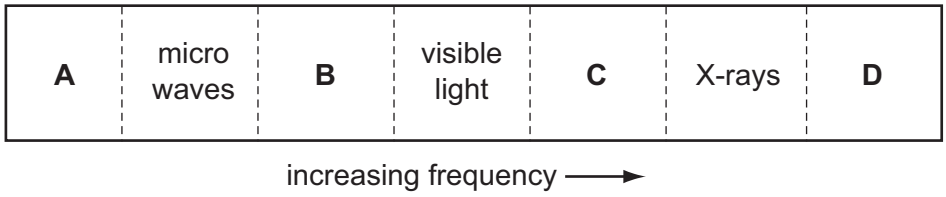

The diagram shows the spectrum of electromagnetic waves.

Which labelled region represents gamma rays?

40 Which nuclear process occurs in the Sun, and which process is used in a nuclear power station?

	in the Sun	in a nuclear power station
A	fission	fission
B	fission	fusion
C	fusion	fission
D	fusion	fusion

BLANK PAGE

BLANK PAGE

DATA SHEET
The Periodic Table of the Elements

Group I	Group II											Group III	Group IV	Group V	Group VI	Group VII	Group 0
							1 **H** Hydrogen 1										4 **He** Helium 2
7 **Li** Lithium 3	9 **Be** Beryllium 4											11 **B** Boron 5	12 **C** Carbon 6	14 **N** Nitrogen 7	16 **O** Oxygen 8	19 **F** Fluorine 9	20 **Ne** Neon 10
23 **Na** Sodium 11	24 **Mg** Magnesium 12											27 **Al** Aluminium 13	28 **Si** Silicon 14	31 **P** Phosphorus 15	32 **S** Sulfur 16	35.5 **Cl** Chlorine 17	40 **Ar** Argon 18
39 **K** Potassium 19	40 **Ca** Calcium 20	45 **Sc** Scandium 21	48 **Ti** Titanium 22	51 **V** Vanadium 23	52 **Cr** Chromium 24	55 **Mn** Manganese 25	56 **Fe** Iron 26	59 **Co** Cobalt 27	59 **Ni** Nickel 28	64 **Cu** Copper 29	65 **Zn** Zinc 30	70 **Ga** Gallium 31	73 **Ge** Germanium 32	75 **As** Arsenic 33	79 **Se** Selenium 34	80 **Br** Bromine 35	84 **Kr** Krypton 36
85 **Rb** Rubidium 37	88 **Sr** Strontium 38	89 **Y** Yttrium 39	91 **Zr** Zirconium 40	93 **Nb** Niobium 41	96 **Mo** Molybdenum 42	**Tc** Technetium 43	101 **Ru** Ruthenium 44	103 **Rh** Rhodium 45	106 **Pd** Palladium 46	108 **Ag** Silver 47	112 **Cd** Cadmium 48	115 **In** Indium 49	119 **Sn** Tin 50	122 **Sb** Antimony 51	128 **Te** Tellurium 52	127 **I** Iodine 53	131 **Xe** Xenon 54
133 **Cs** Caesium 55	137 **Ba** Barium 56	139 **La** Lanthanum 57 *	178 **Hf** Hafnium 72	181 **Ta** Tantalum 73	184 **W** Tungsten 74	186 **Re** Rhenium 75	190 **Os** Osmium 76	192 **Ir** Iridium 77	195 **Pt** Platinum 78	197 **Au** Gold 79	201 **Hg** Mercury 80	204 **Tl** Thallium 81	207 **Pb** Lead 82	209 **Bi** Bismuth 83	**Po** Polonium 84	**At** Astatine 85	**Rn** Radon 86
Fr Francium 87	226 **Ra** Radium 88	227 **Ac** Actinium 89 †															

140 **Ce** Cerium 58	141 **Pr** Praseodymium 59	144 **Nd** Neodymium 60	**Pm** Promethium 61	150 **Sm** Samarium 62	152 **Eu** Europium 63	157 **Gd** Gadolinium 64	159 **Tb** Terbium 65	162 **Dy** Dysprosium 66	165 **Ho** Holmium 67	167 **Er** Erbium 68	169 **Tm** Thulium 69	173 **Yb** Ytterbium 70	175 **Lu** Lutetium 71
232 **Th** Thorium 90	**Pa** Protactinium 91	238 **U** Uranium 92	**Np** Neptunium 93	**Pu** Plutonium 94	**Am** Americium 95	**Cm** Curium 96	**Bk** Berkelium 97	**Cf** Californium 98	**Es** Einsteinium 99	**Fm** Fermium 100	**Md** Mendelevium 101	**No** Nobelium 102	**Lr** Lawrencium 103

*58-71 Lanthanoid series
†90-103 Actinoid series

Key

a
X
b

a = relative atomic mass
X = atomic symbol
b = proton (atomic) number

The volume of one mole of any gas is 24 dm^3 at room temperature and pressure (r.t.p.).

Permission to reproduce items where third-party owned material protected by copyright is included has been sought and cleared where possible. Every reasonable effort has been made by the publisher (UCLES) to trace copyright holders, but if any items requiring clearance have unwittingly been included, the publisher will be pleased to make amends at the earliest possible opportunity.

University of Cambridge International Examinations is part of the Cambridge Assessment Group. Cambridge Assessment is the brand name of University of Cambridge Local Examinations Syndicate (UCLES), which is itself a department of the University of Cambridge.

© UCLES 2011