SMART EXAM RESOURCES
TOPIC: NUMBERS
SUB-TOPIC:SETS
SET-1-QP-MS

www.smartexamresources.

1

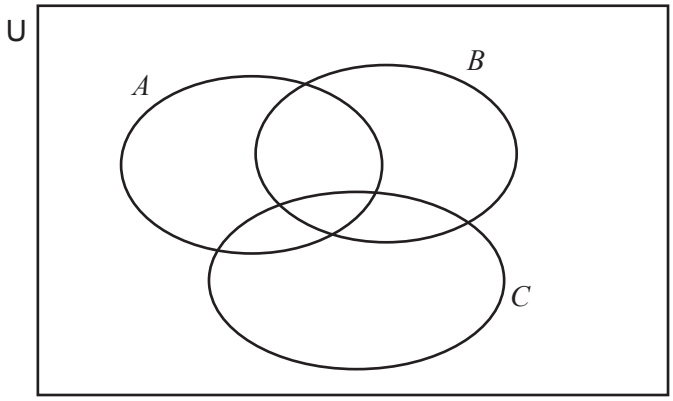

(a) On the Venn Diagram, shade the set $A \cap B \cap C'$.

[1]

(b)

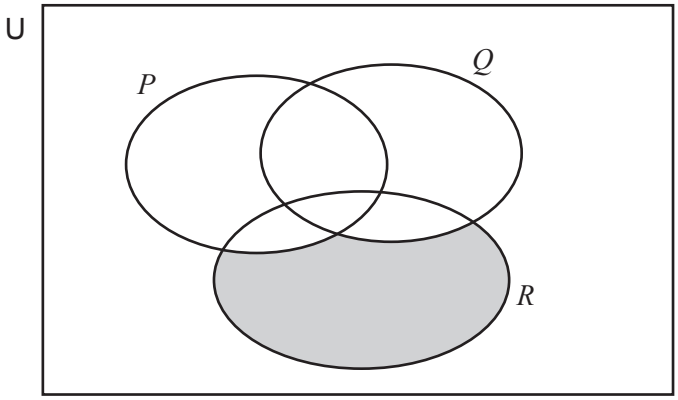

Use set notation to describe the shaded region.

..... [1]

MARK SCHEME:

(a)	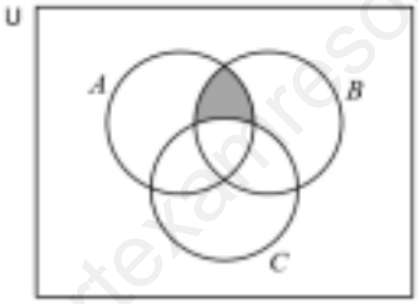	**1**	
(b)	$(P \cup Q)' \cap R$	**1**	

www.smartexamresources.

2

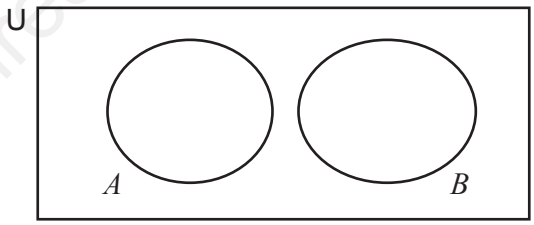

On the Venn diagram, shade $A \cup B$.

[1]

www.smartexamresources.

MARK SCHEME:

	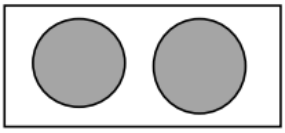	1	

www.smartexamresources.

3

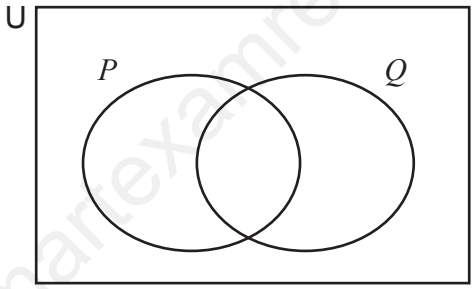

(a) Shade $P \cup Q$.

[1]

(b)

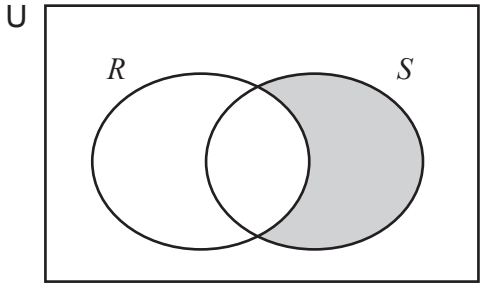

Describe the shaded area using set notation.

..... [1]

(c)

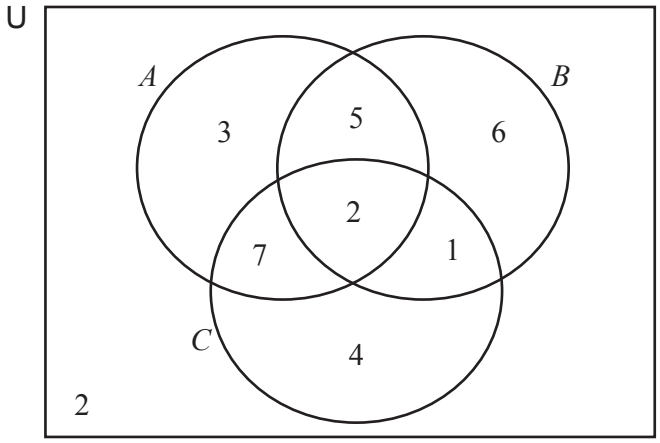

The Venn diagram shows the number of elements in each subset.

Find $n((B' \cap C) \cap A)$.

..... [1]

www.smartexamresources.

MARK SCHEME:

(a)	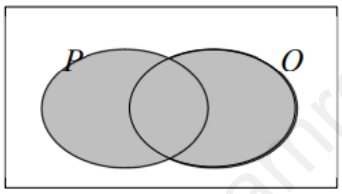	**1**	
(b)	$R' \cap S$ oe	**1**	
(c)	7 only	**1**	

www.smartexamresources.

4 **(a)** In each Venn diagram, shade the given set.

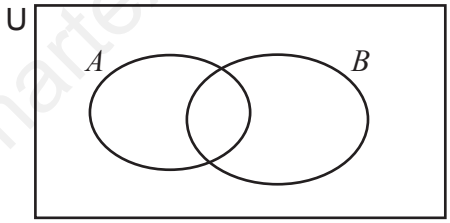

$A \cup B$

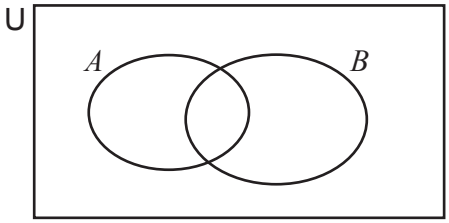

$(A \cap B)'$

[2]

(b)

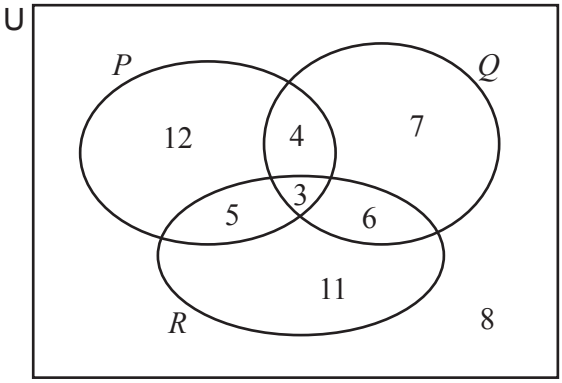

In this Venn diagram, the number of elements in each of the subsets is shown.

Find.

(i) $n(P \cup (Q \cap R))$

..... [1]

(ii) $n((P \cup Q) \cap R')$

..... [1]

www.smartexamresources.

MARK SCHEME:

(a)	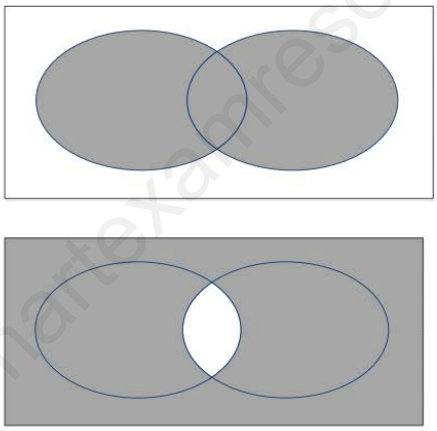	**2**	**B1** for each
(b)(i)	30	**1**	
(b)(ii)	23	**1**	

www.smartexamresources.

5

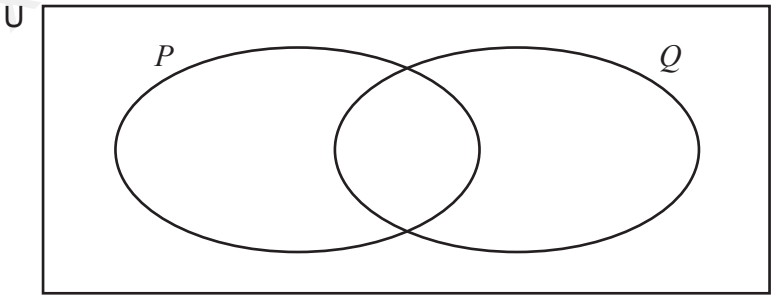

(a) Shade the region $(P \cup Q)'$.

[1]

(b)

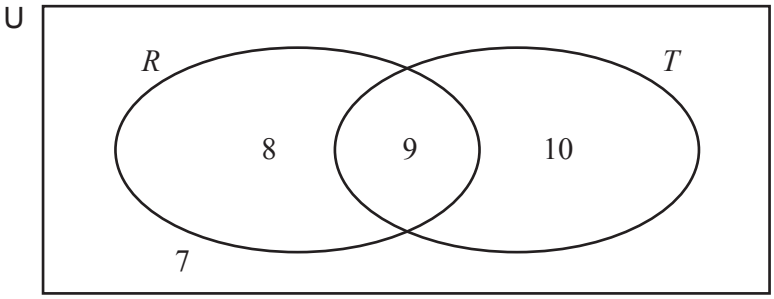

The Venn diagram shows the number of elements in each region.

Find $n(R \cap T')$.

..... [1]

(c)

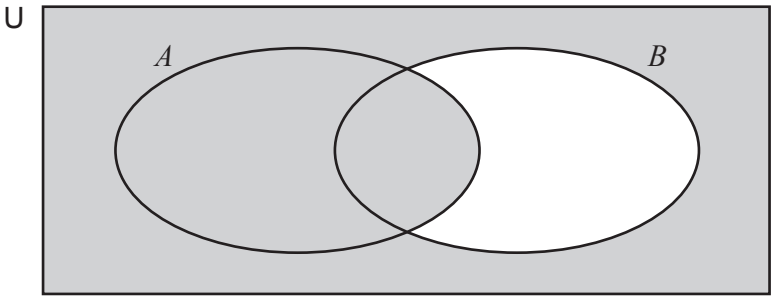

Use set notation to describe the shaded region.

..... [1]

www.smartexamresources.

MARK SCHEME:

(a)	Correct shading 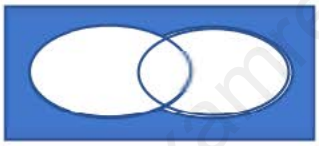	1	
(b)	8	1	
(c)	$A \cup B'$ oe	1	

www.smartexamresources.

6

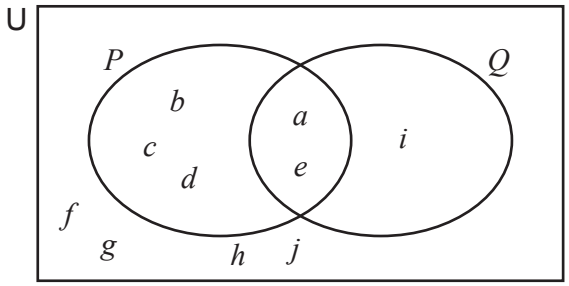

$U = \{a, b, c, d, e, f, g, h, i, j\}$

Complete each statement.

(a) $(P \cup Q)' = \{.....\}$ [1]

(b) $\{a, e\} = P.....Q$ [1]

(c) $n(P' \cup Q) = ...$ [1]

www.smartexamresources.

MARK SCHEME:

(a)	f, g, h, j	1	
(b)	$\cap$	1	
(c)	7	1	

www.smartexamresources.

7 On the Venn diagrams, shade the given subsets.

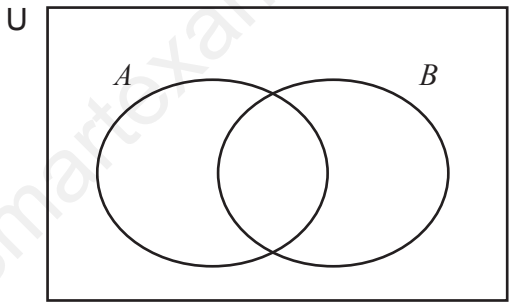

$A \cup B$

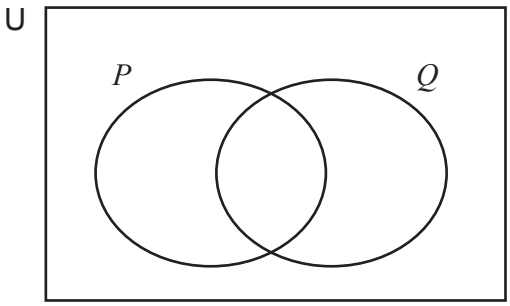

$(P' \cap Q) \cup (P \cap Q')$

[2]

www.smartexamresources.

MARK SCHEME:

	Correct shading 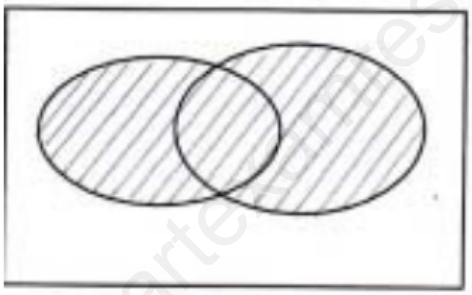 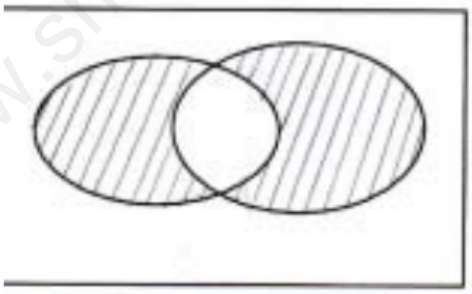	2	**B1** for each

www.smartexamresources.com

8 Shade the given region on the Venn diagram.

(a)

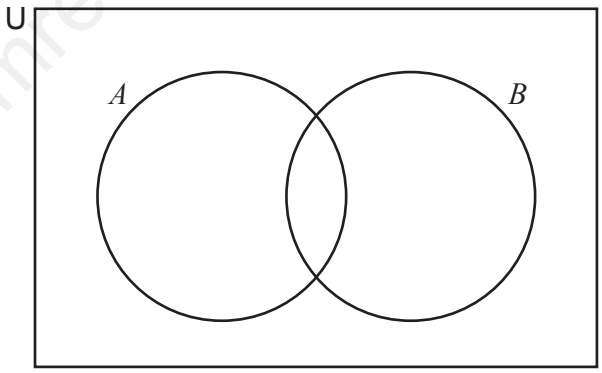

$A' \cap B'$

[1]

(b)

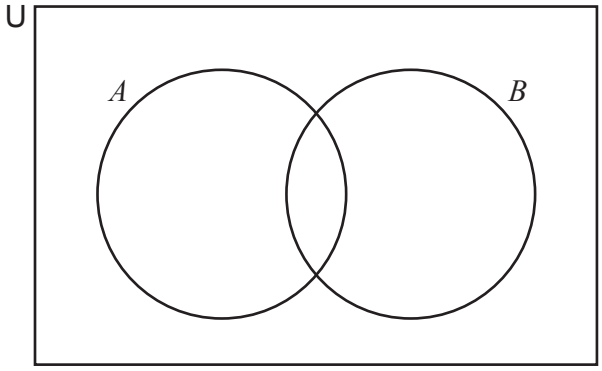

$(A \cup B')'$

[1]

www.smartexamresources.

MARK SCHEME:

(a)	Correct sketch 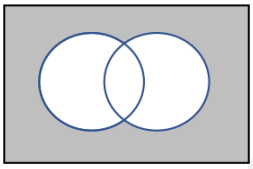	1	
(b)	Correct sketch 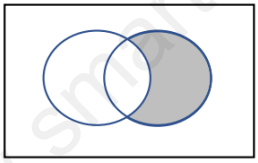	1	

www.smartexamresources.